18

dieciocho

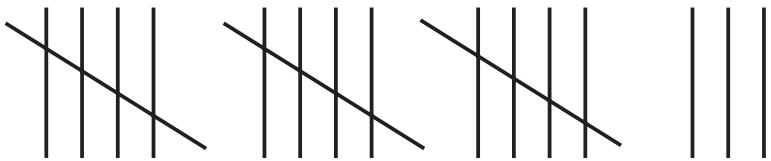

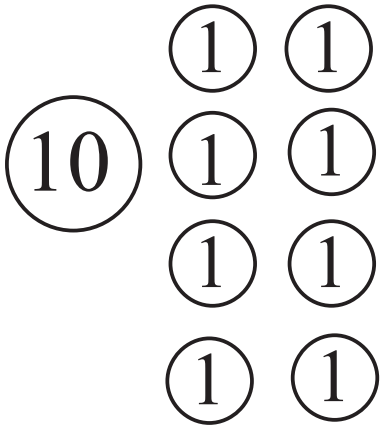

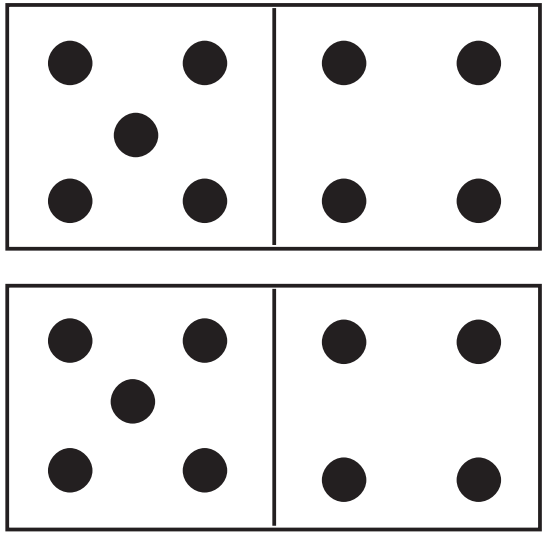

XVIII

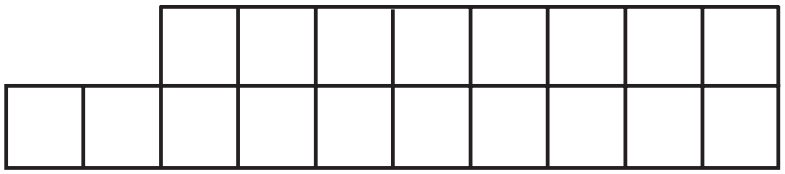

© CIMT, University of Exeter

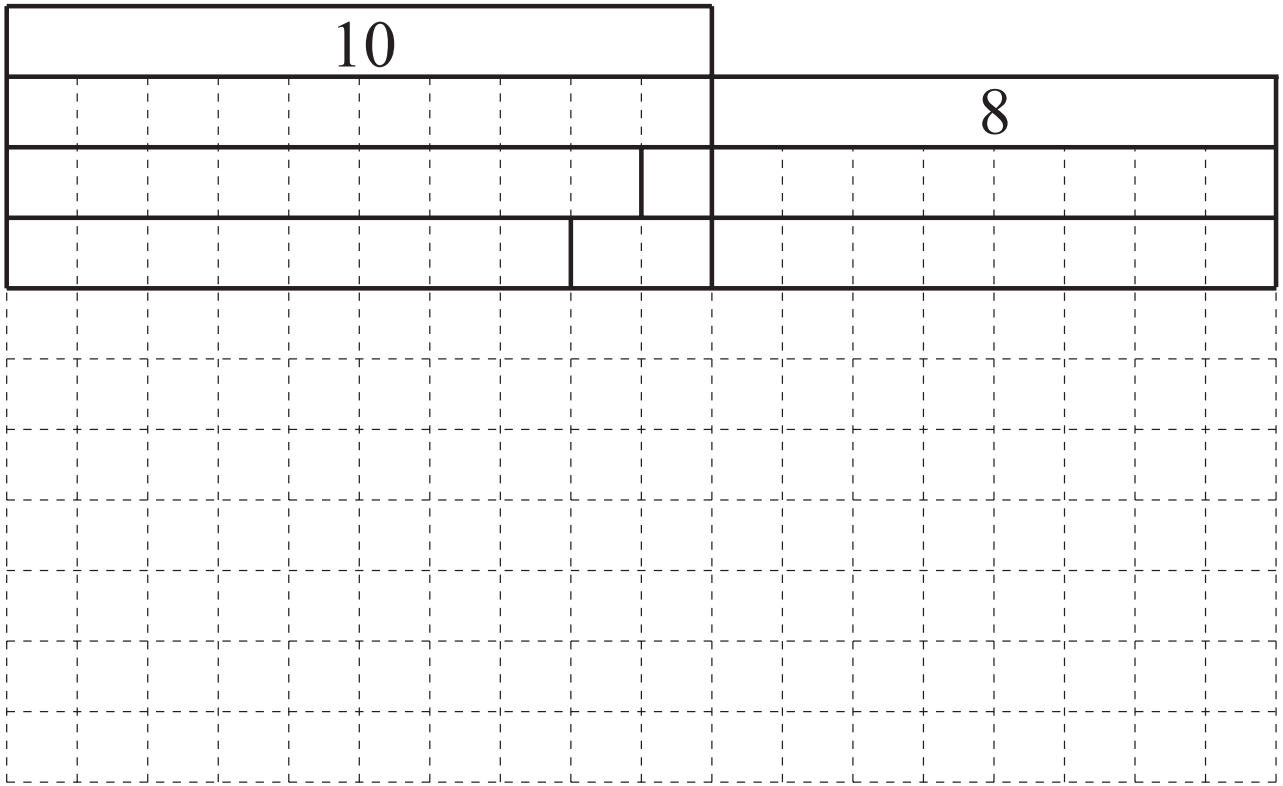

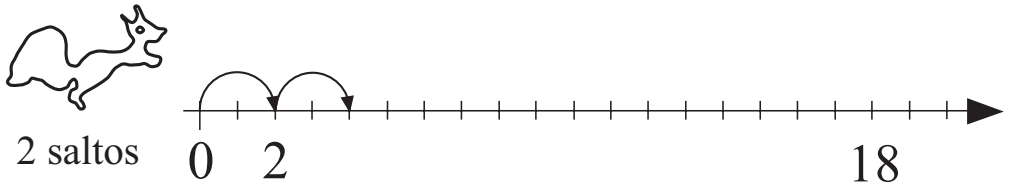

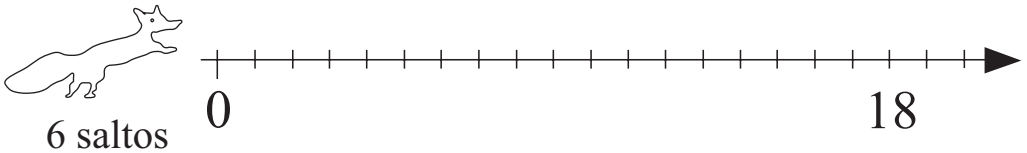

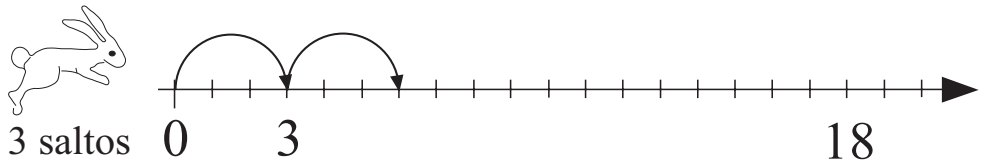

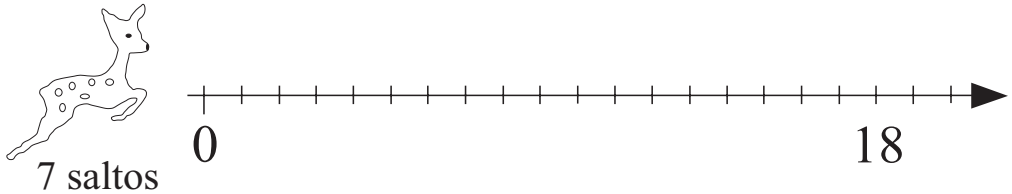

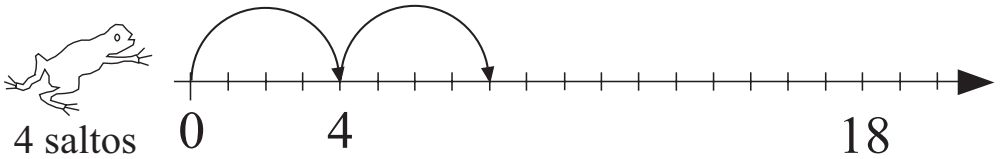

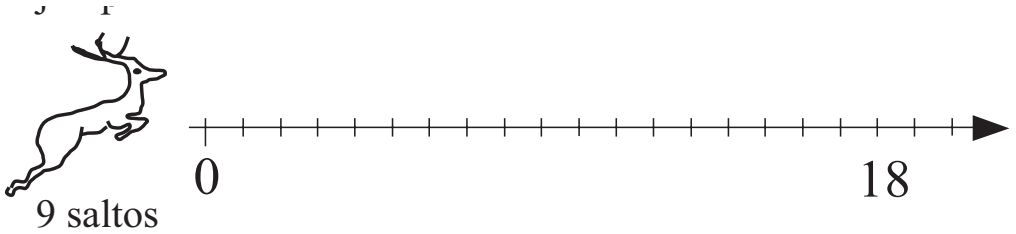

$10 + 8 = 18$
$9 + 1 + 8 = 9 + 9 = 18$
$8 + 2 + 8 = 8 + 10 = 18$

© CIMT, University of Exeter

© CIMT, University of Exeter

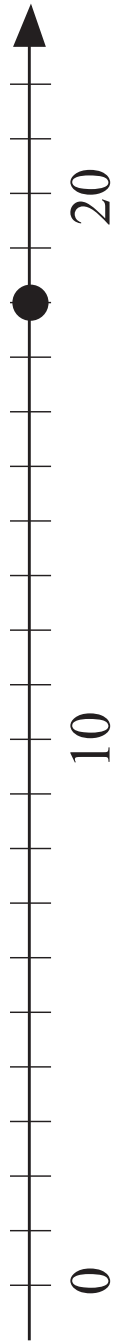

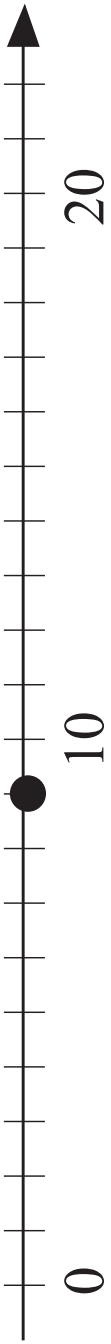

$b + b = 18$ $\quad b =$ ☐

$17 < a < 19$ $\quad a :$ ☐

$9 \leq s < 10$ $\quad s :$ ☐

$11 < u + 3 < 13$ $\quad u :$ ☐

$20 - k = 11$ $\quad k =$ ☐

© CIMT, University of Exeter

19

diecinueve

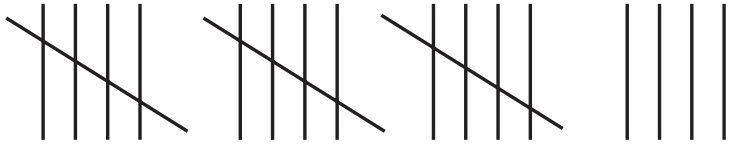

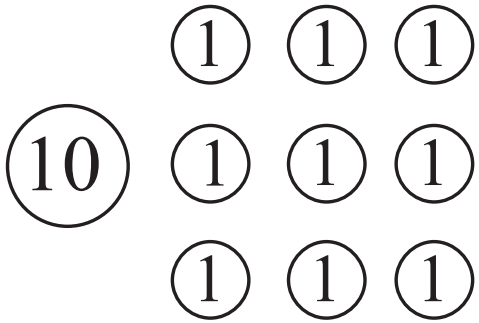

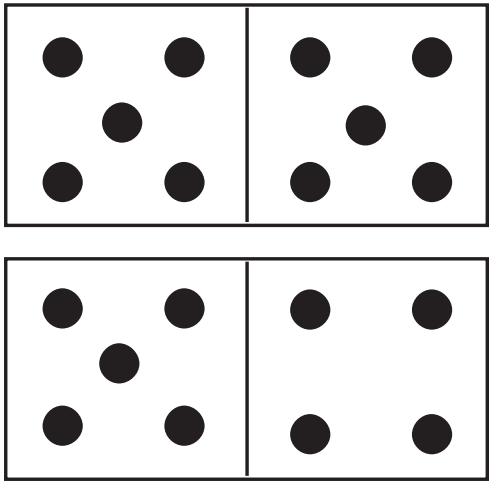

XIX

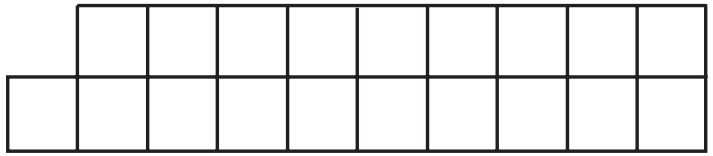

© CIMT, University of Exeter

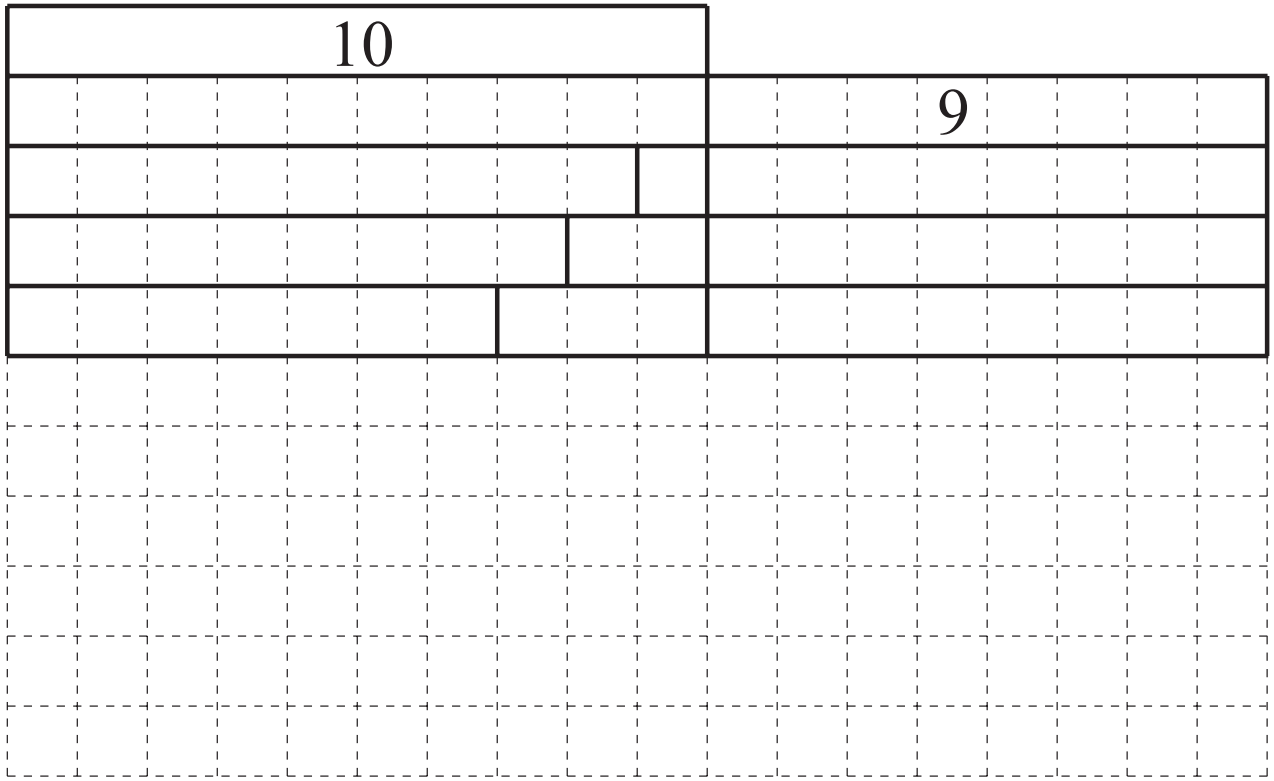

$10 + 9 = 19$

$9 + 1 + 9 = 9 + 10 = 19$

$8 + 2 + 9 = 8 + 11 = 19$

© CIMT, University of Exeter

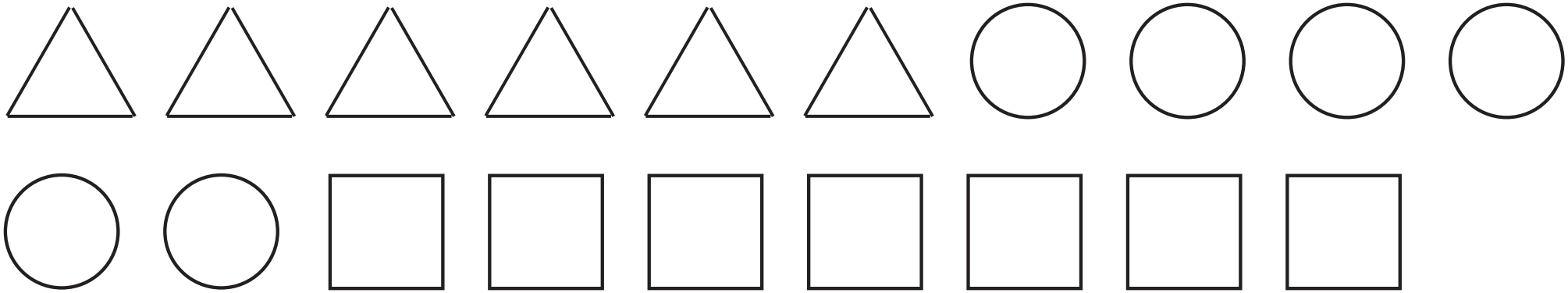

LP 143/5

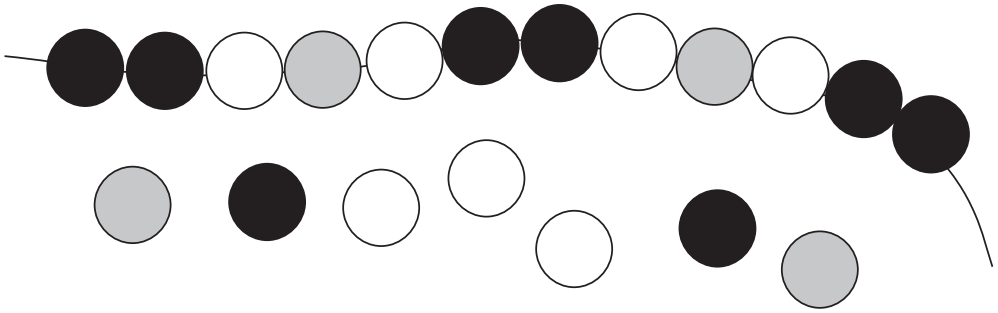

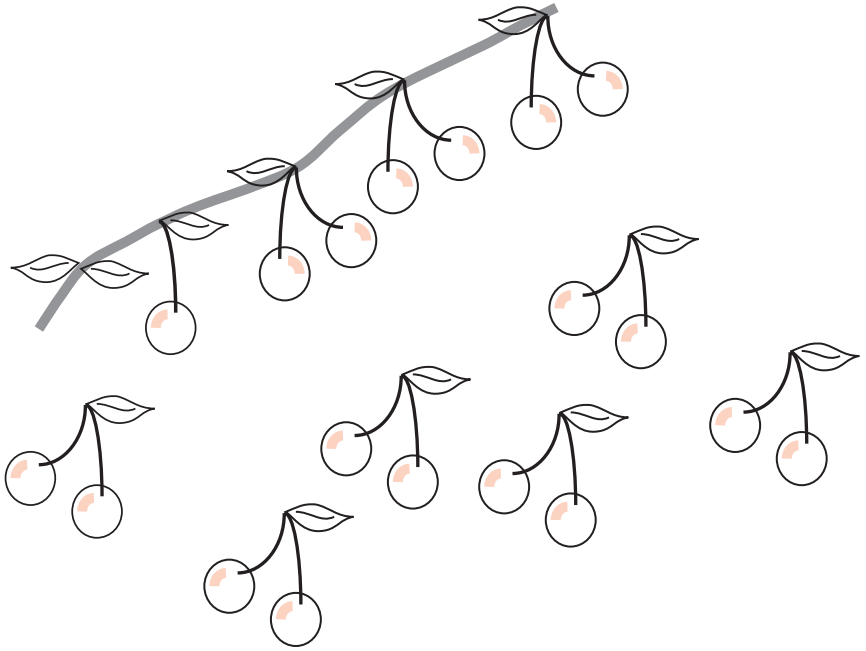

LP 143/6a

© CIMT, University of Exeter

$4 + 7 + 8 = \square\square$	$\square\square - 7 = 4 + 8$
$19 - 4 - 7 = \square$	$19 - 12 = \square$
$19 - 7 = \square\square$	$\square\square - 4 - 8 = 7$
$7 + 12 = \square\square$	$12 + 7 = \square\square$
$\square + 7 = 19 - 4$	$19 - \square = 12$
$7 + \square + 4 = 19$	$19 - \square\square = 7$

© CIMT, University of Exeter

costo de1 ramo	5	7			9			
costo de 2 ramos	10		8	12				
dinero restante						3	13	

© CIMT, University of Exeter

números de 1 dígito mayor que 5

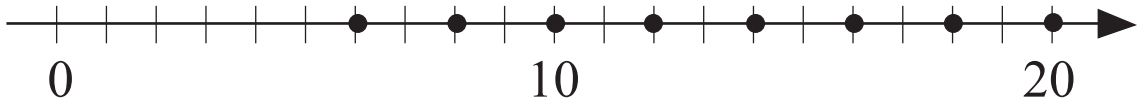

números pares mayores que 5

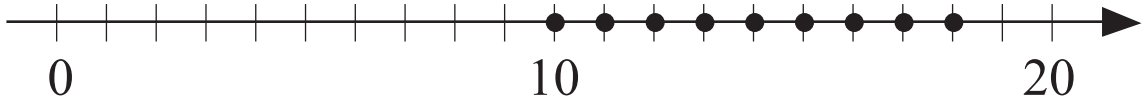

números de 2 dígitos menores que 19

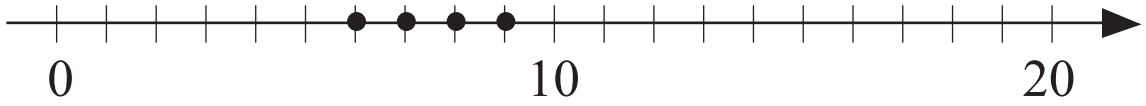

números impares no menores que 19

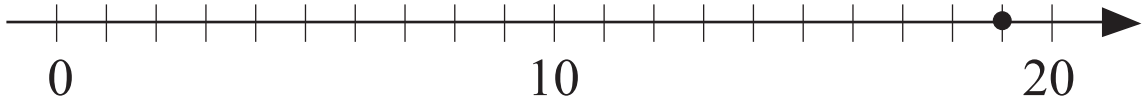

© CIMT, University of Exeter

$16 < n < 20$ $\quad n$:

$18 > a - 2 > 14$ $\quad a$:

$13 < b < 18$ $\quad b$:

$14 \leq s \leq 17$ $\quad s$:

$15 \leq u + 1 \leq 18$ $\quad k$:

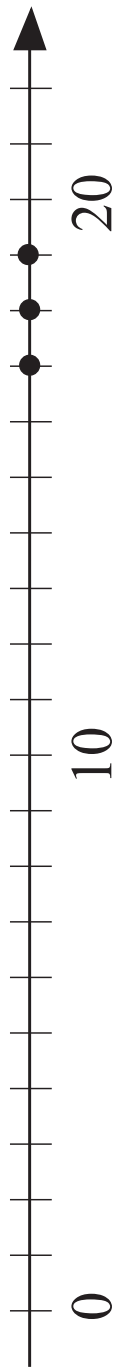

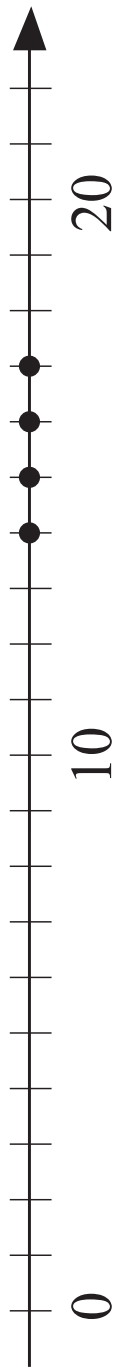

© CIMT, University of Exeter

	+	
=	19	+
	+	

9		5
=	19	
7		8

	+		+	
−		+		−
	=	19	−	
−		+		−
	+		+	

3		5	−	7
	3	−	4	
2	=	19	−	1
		+		
4		5		2

© CIMT, University of Exeter

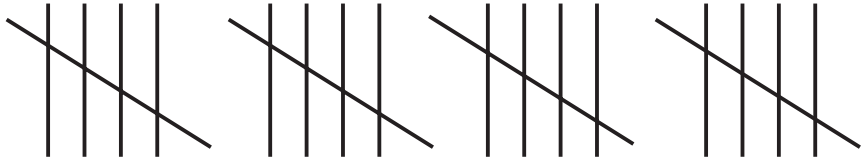

20

veinte

10

10

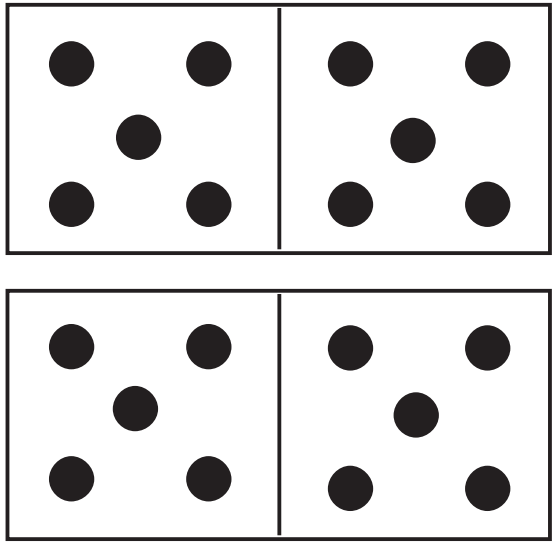

XX

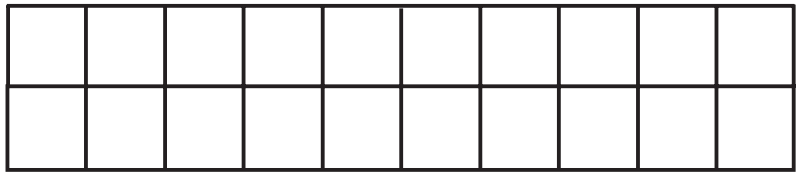

© CIMT, University of Exeter

$a + b =$ ☐☐ ☐☐☐☐☐☐ ☐☐☐☐☐☐

a	1	5	14		2	9	11		13		8	10			7		17		19		0
b	19			5				8		17			4	16		14		2		0	

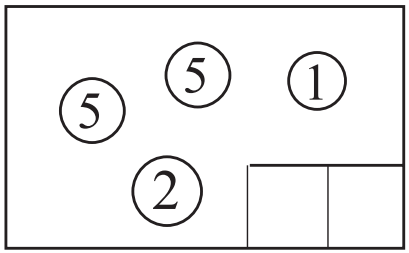

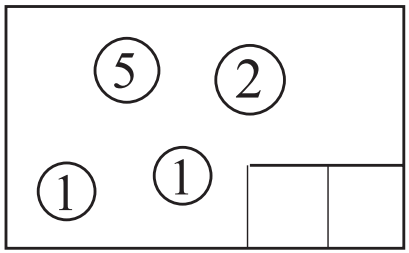

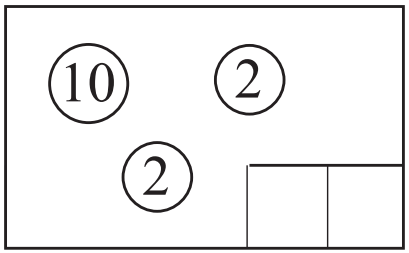

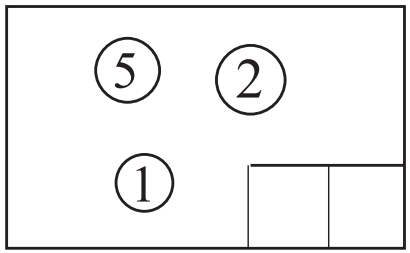

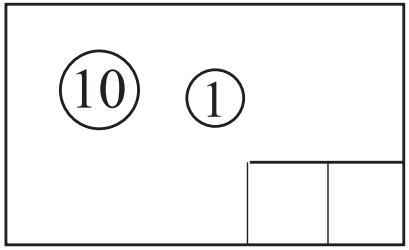

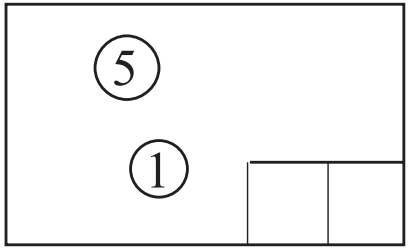

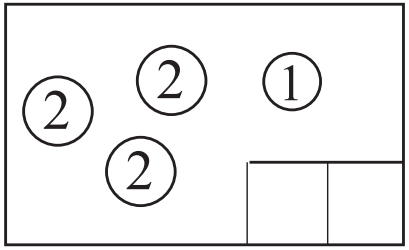

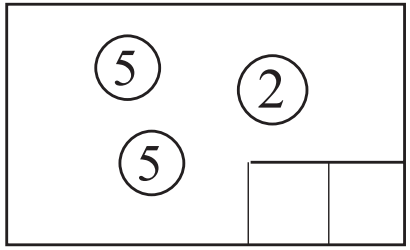

LP 146/4

LP 146/5

© CIMT, University of Exeter

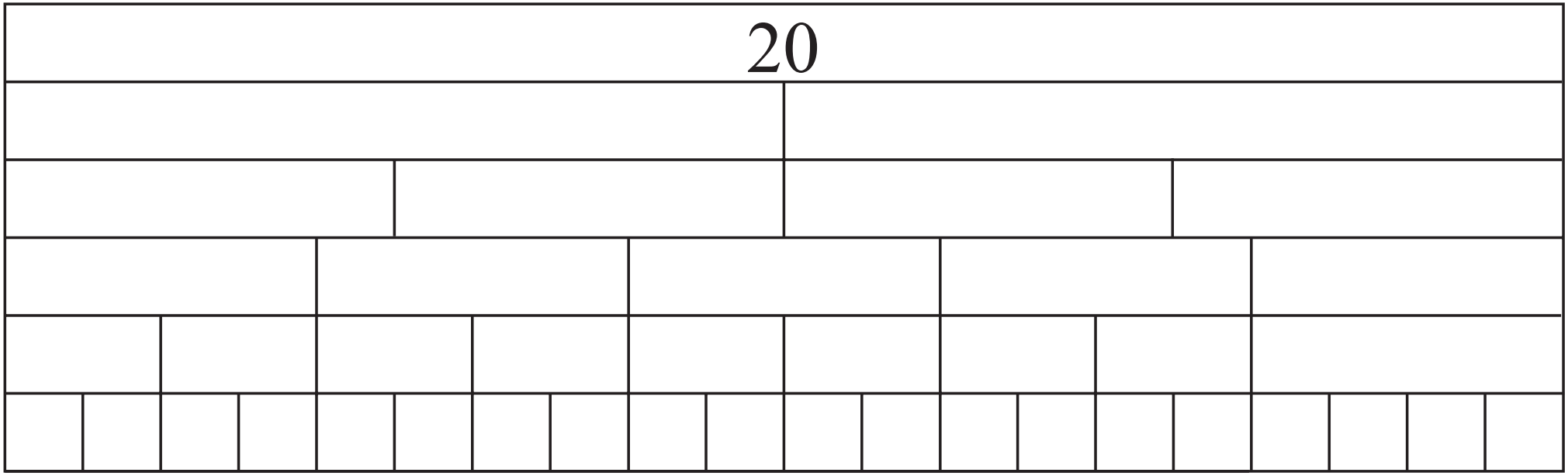

20 es dos veces → ← es la mitad de

10 es dos veces → ← es la mitad de

4 es dos veces → ← es la mitad de

es dos veces → ← es la mitad de 1

© CIMT, University of Exeter

a	9	3		8	2		7	8	9	11	9		2		7
b	1	2	3	6	6	2		3	9	4	4	8	7	5	7
c	10		5			14	5					8		6	

LP 147/6

a)

20 $\xrightarrow{-8}$ ☐☐ $\xrightarrow{-6}$ ☐☐

b)

☐☐ $\xrightarrow{+5}$ 15 $\xrightarrow{+5}$ ☐☐

c)

20 $\xrightarrow{-9}$ ☐☐ $\xrightarrow{-7}$ ☐☐

d)

☐☐ $\xrightarrow{+4}$ 18 $\xrightarrow{-7}$ ☐☐

LP 148/4

© CIMT, University of Exeter

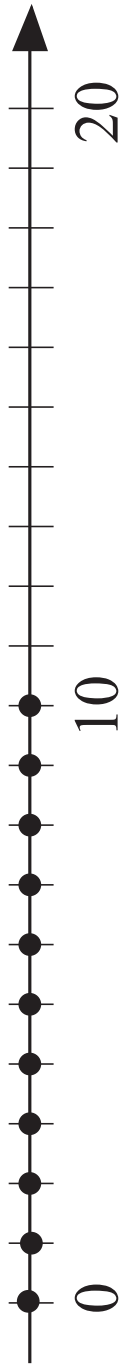

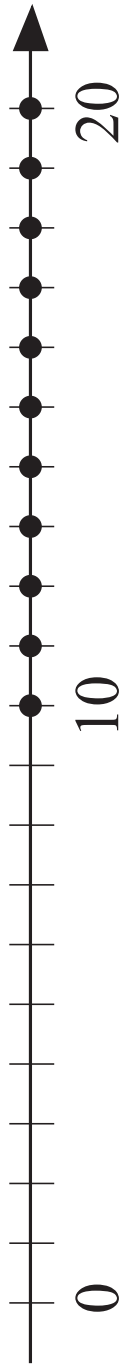

$20 - s > 9$ $\quad s:$

$20 - a < 11$ $\quad a:$

$r + r \leq 20$ $\quad r:$

$z + 9 < 20$ $\quad z:$

$k - 9 > 0$ $\quad k:$

© CIMT, University of Exeter

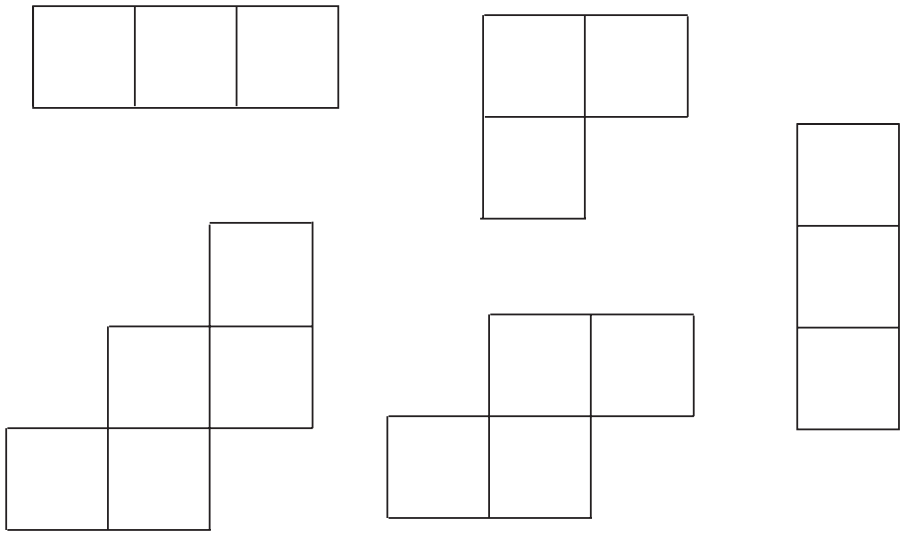

3	8	5	9	2	8	4	3	0	9
7	4	1	7	1	8	6	9	7	9
7	3	8	7	9	1	6	9	3	2
3	0	7	9	3	8	7	1	8	8
8	7	3	6	3	7	0	9	5	8
8	6	7	5	9	2	7	7	6	5

© CIMT, University of Exeter

a)

$$\underbrace{10 + 7}_{\square\square} \;<_3\; \underbrace{10 + \square\square}_{\square\square}$$

b)

$$\underbrace{7 + \square\square}_{\square\square} \;<_2\; \underbrace{9 + 11}_{\square\square}$$

c)

$$\underbrace{20 - 8}_{\square\square} \;=\; \underbrace{20 - \square\square}_{\square\square}$$

d)

$$\underbrace{\square\square - 8}_{\square\square} \;_4{>}\; \underbrace{16 - 8}_{\square\square}$$

© CIMT, University of Exeter

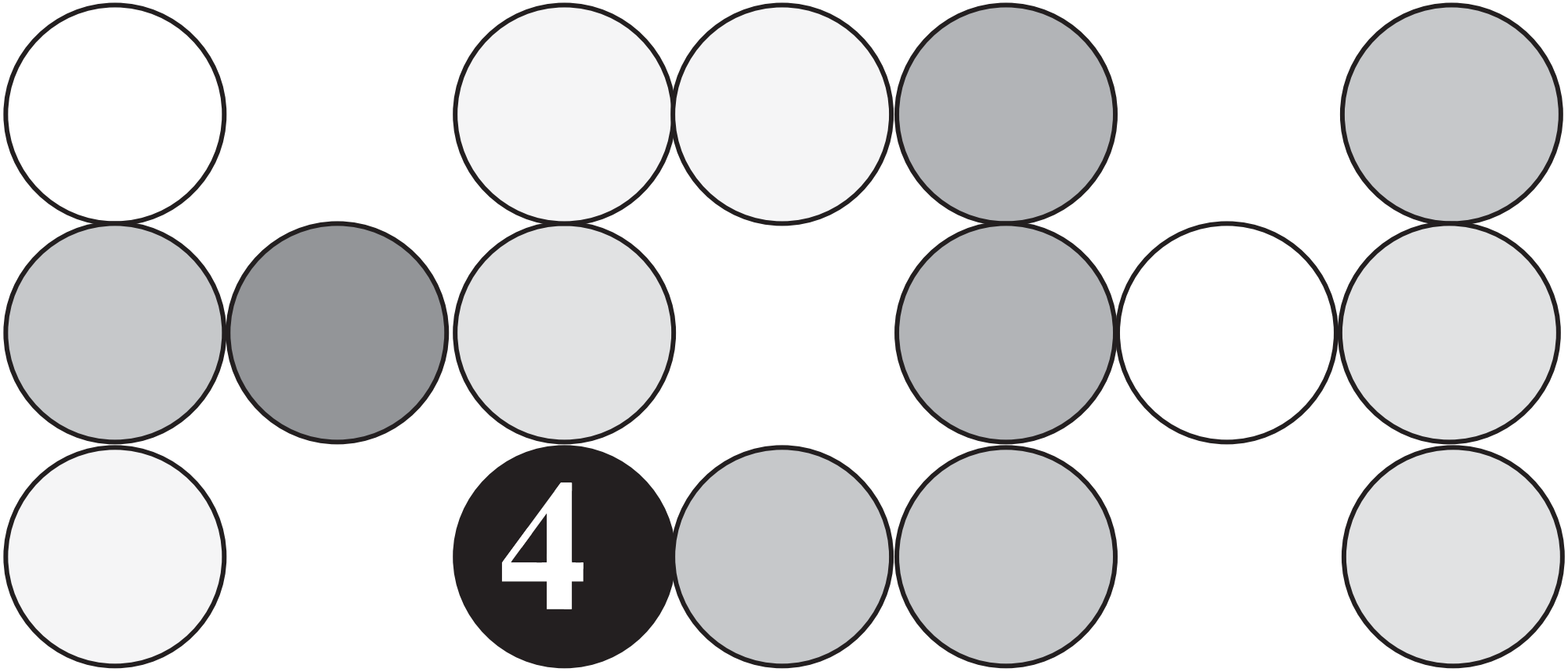

© CIMT, University of Exeter

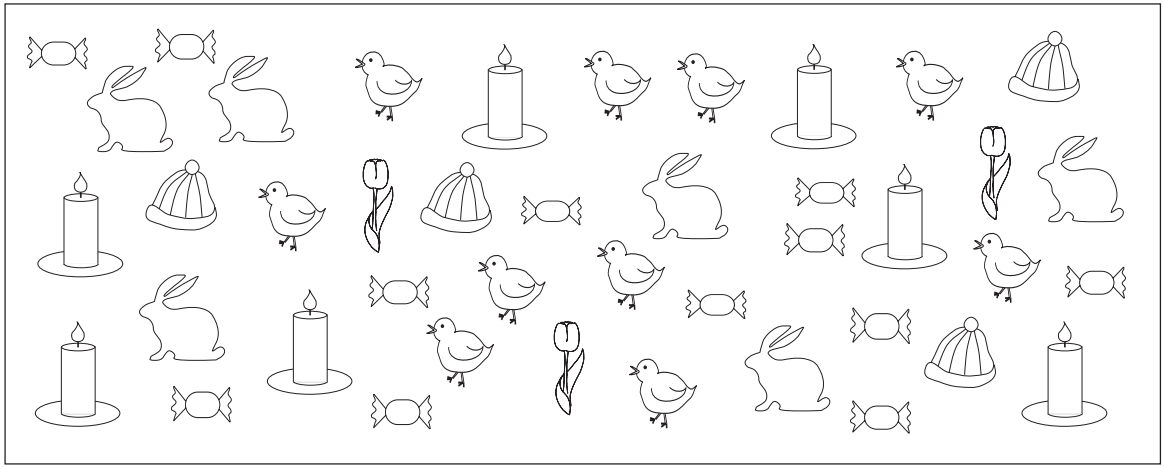

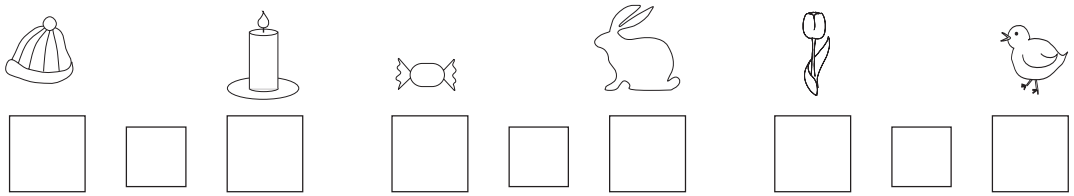

© CIMT, University of Exeter

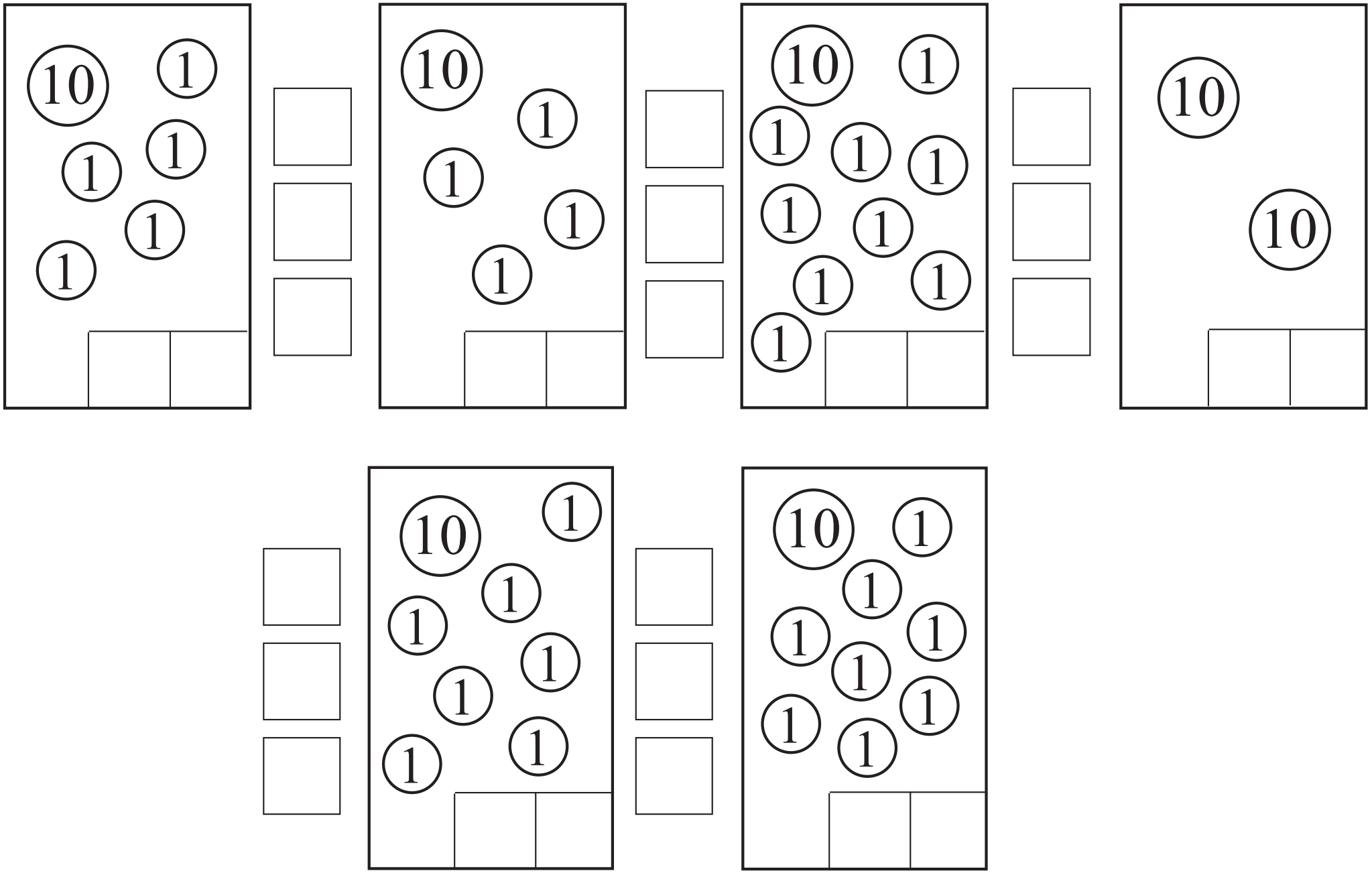

LP 151/5

© CIMT, University of Exeter

Par: R Impar: A 1-dígito: V 2-dígitos: C

6 4 + 2	10 – 6	9 + 4	12 + 8	10 – 5	17 – 7
15 – 7	16 – 7	20 – 6	18 – 3	12 + 4	16 – 11

© CIMT, University of Exeter

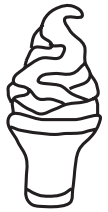

20 p

10 1 1 1 1 1 1 1 1 1 1

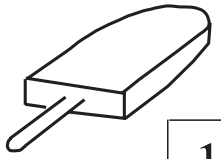

15 p

10 1 1 1 1 1 1 1 1 1 1

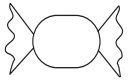

12 p

10 1 1 1 1 1 1 1 1 1 1

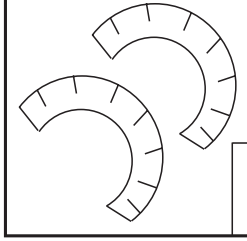

18 p

10 1 1 1 1 1 1 1 1 1 1

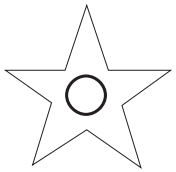

16 p

10 1 1 1 1 1 1 1 1 1 1

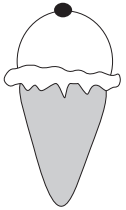

19 p

10 1 1 1 1 1 1 1 1 1 1

© CIMT, University of Exeter

a	6	16	6	1		11	4	14			14	14			
b	2	2	12	7	7			5	15	3		3			
c	8	18	18		18	18	9		19	7	17				

© CIMT, University of Exeter

a)

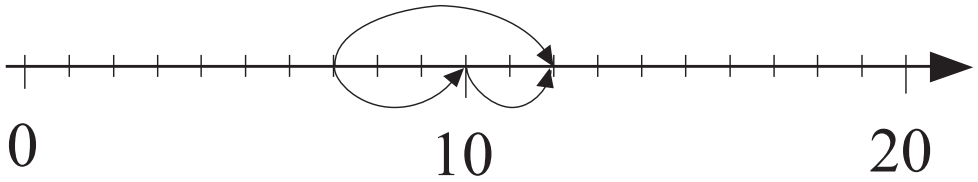

$$7 + 5 = \square\square$$

$$7 + 3 + \square$$

b)

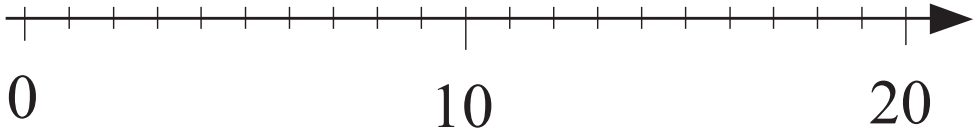

$$6 + 7 = \square\square$$

$$6 + 3 + \square$$

c)

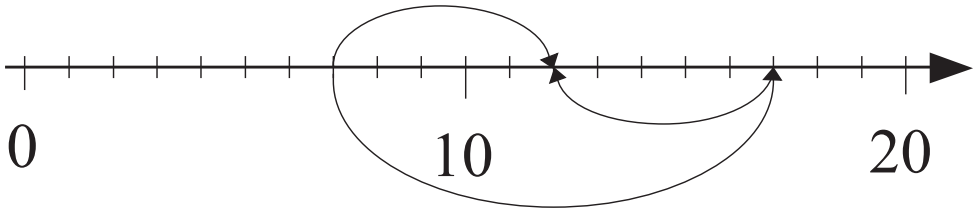

$$7 + 5 = \square\square$$

$$7 + 10 - 5$$

d)

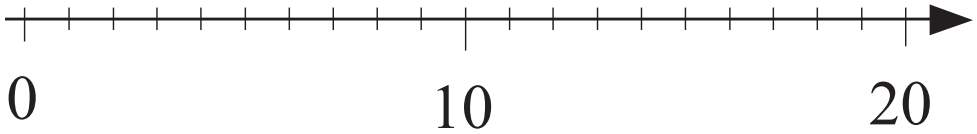

$$6 + 7 = \square\square$$

$$6 + 10 - \square$$

© CIMT, University of Exeter

△	19	15			20	12	6		
□	13	9	8	14				2	

□	=			

△	=			

© CIMT, University of Exeter

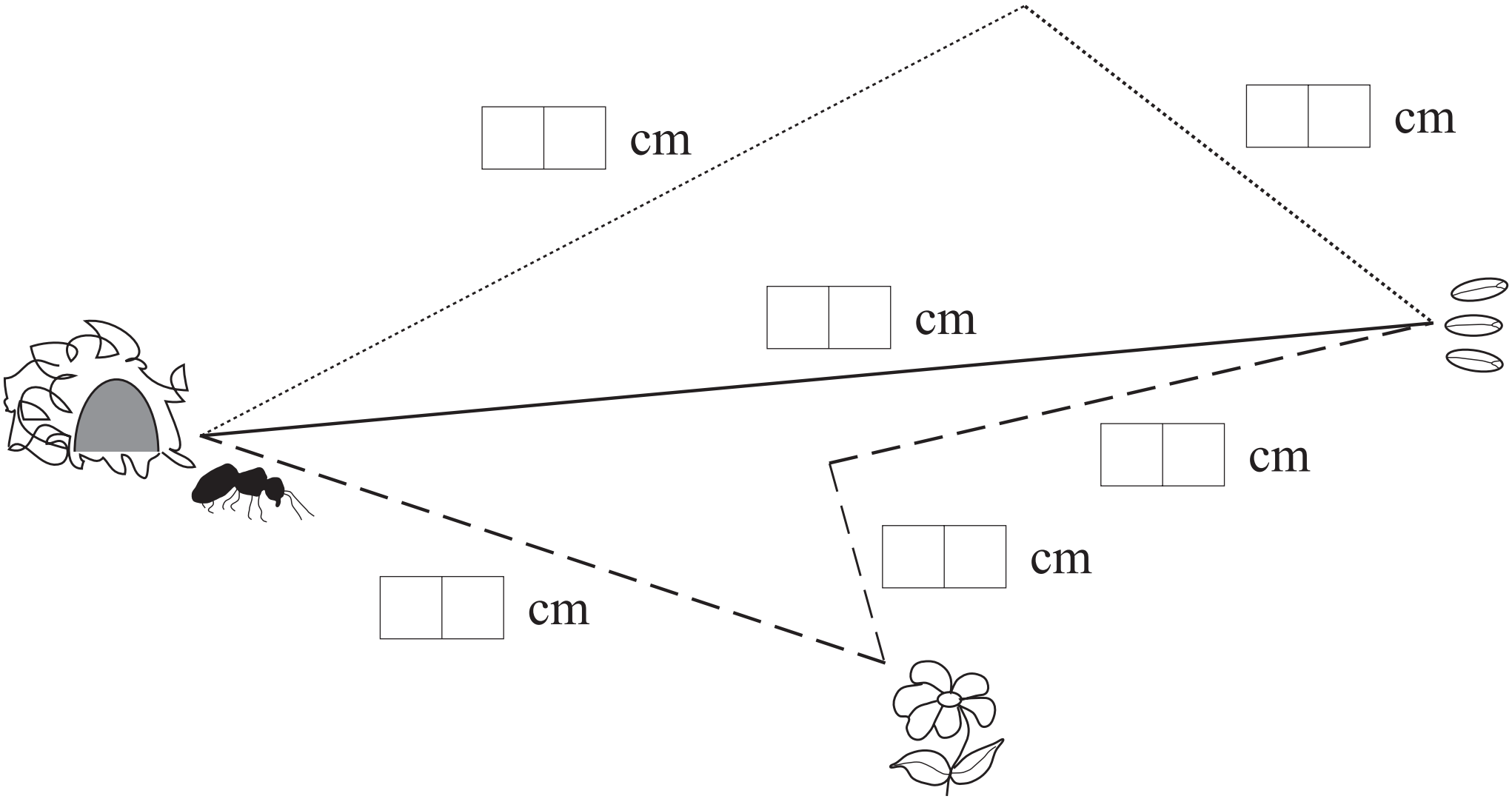

© CIMT, University of Exeter

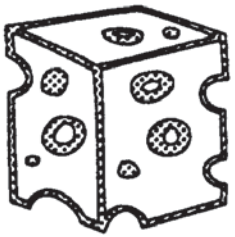

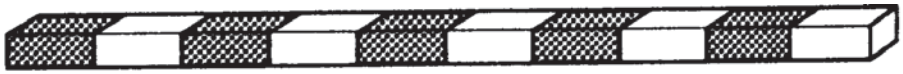

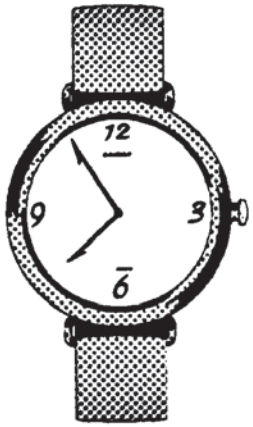

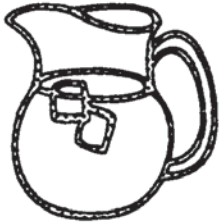

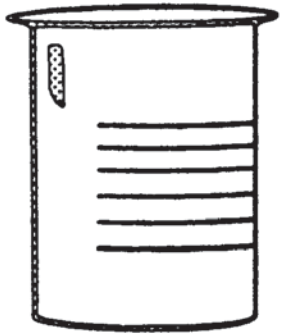

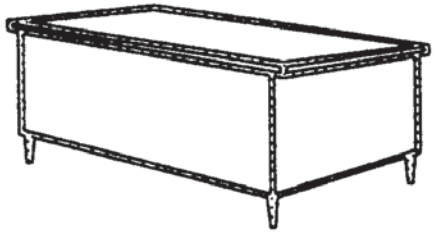

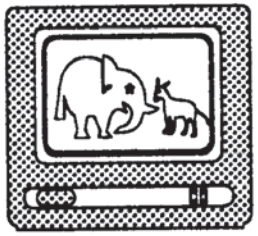

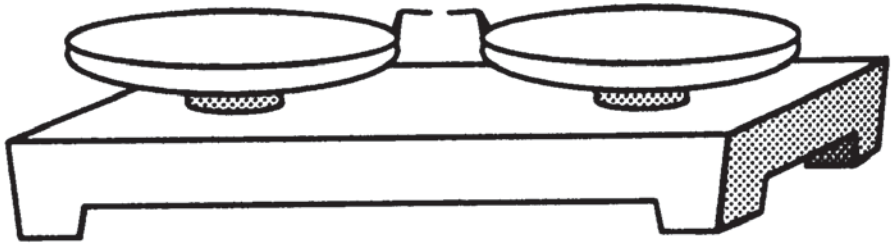

© CIMT, University of Exeter

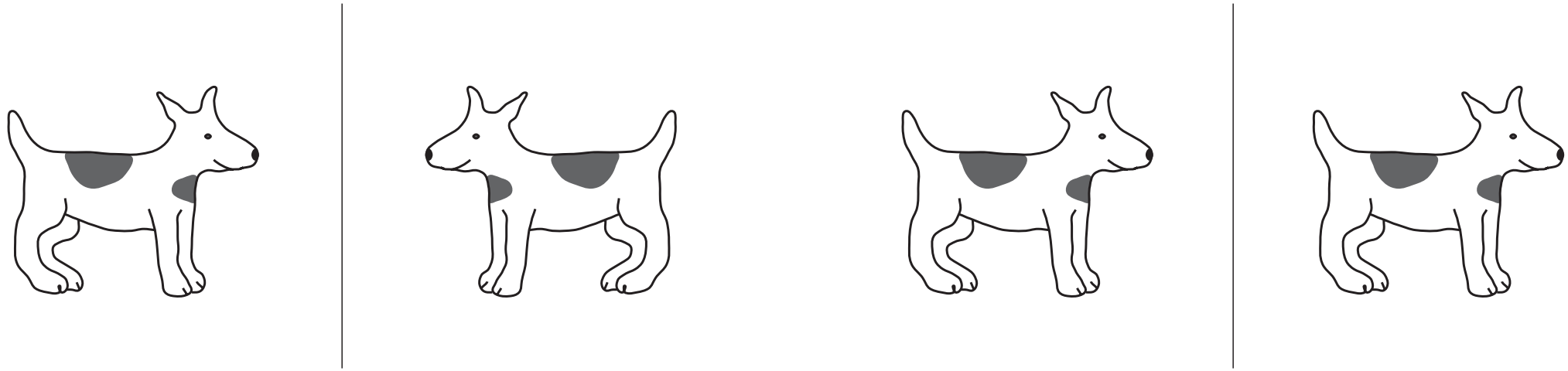

LP 158/2a

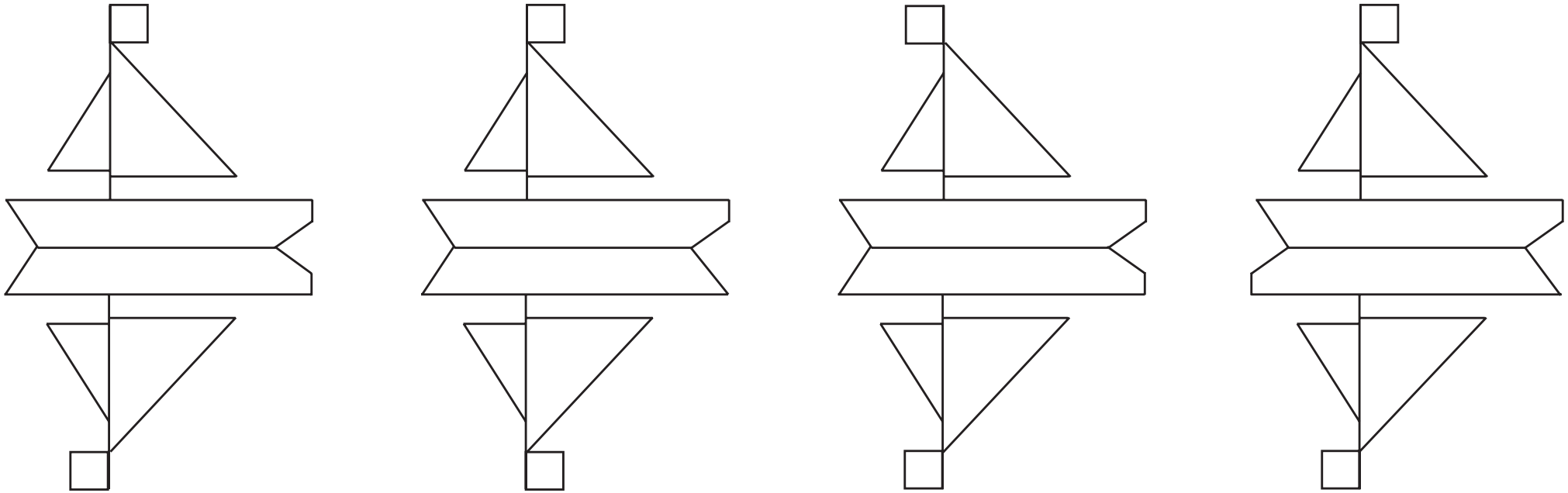

LP 158/2b

© CIMT, University of Exeter

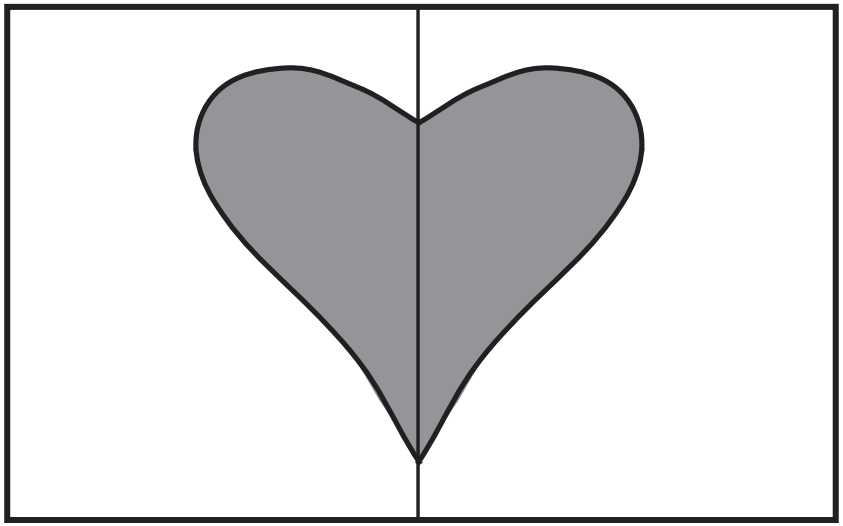

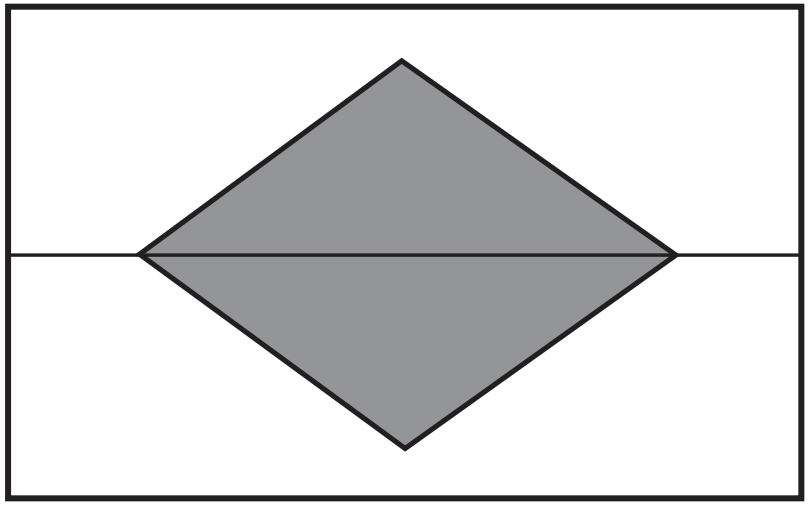

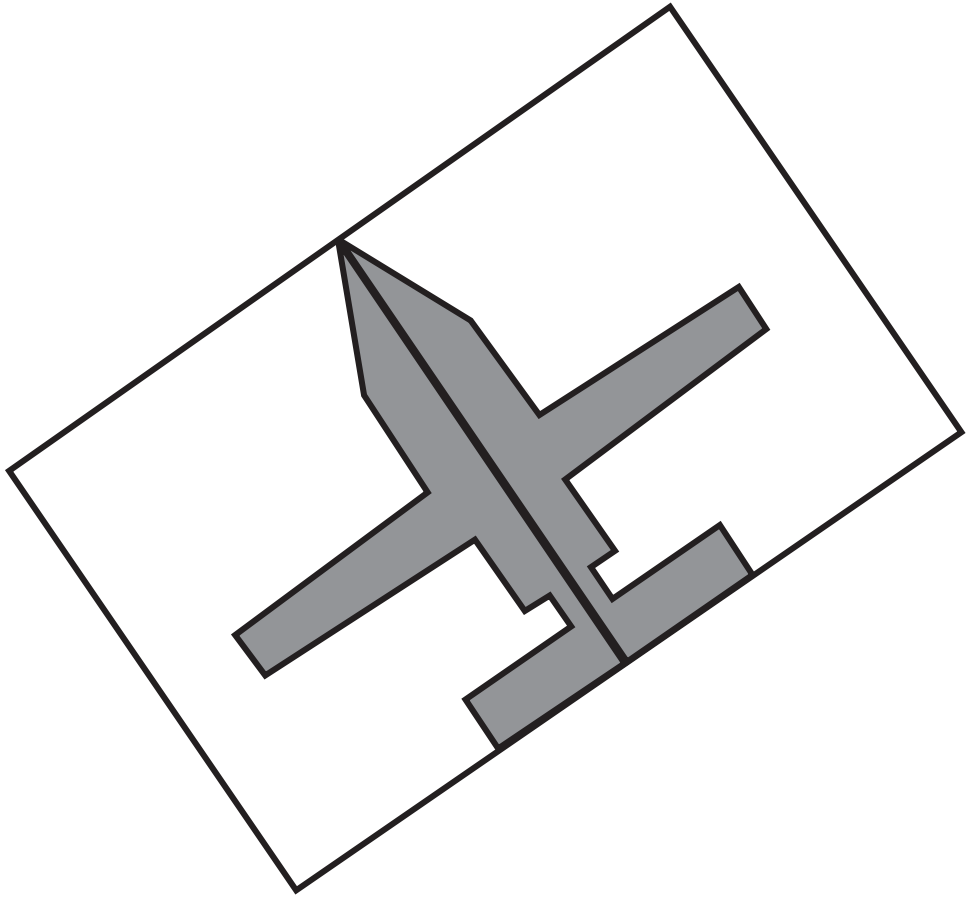

© CIMT, University of Exeter

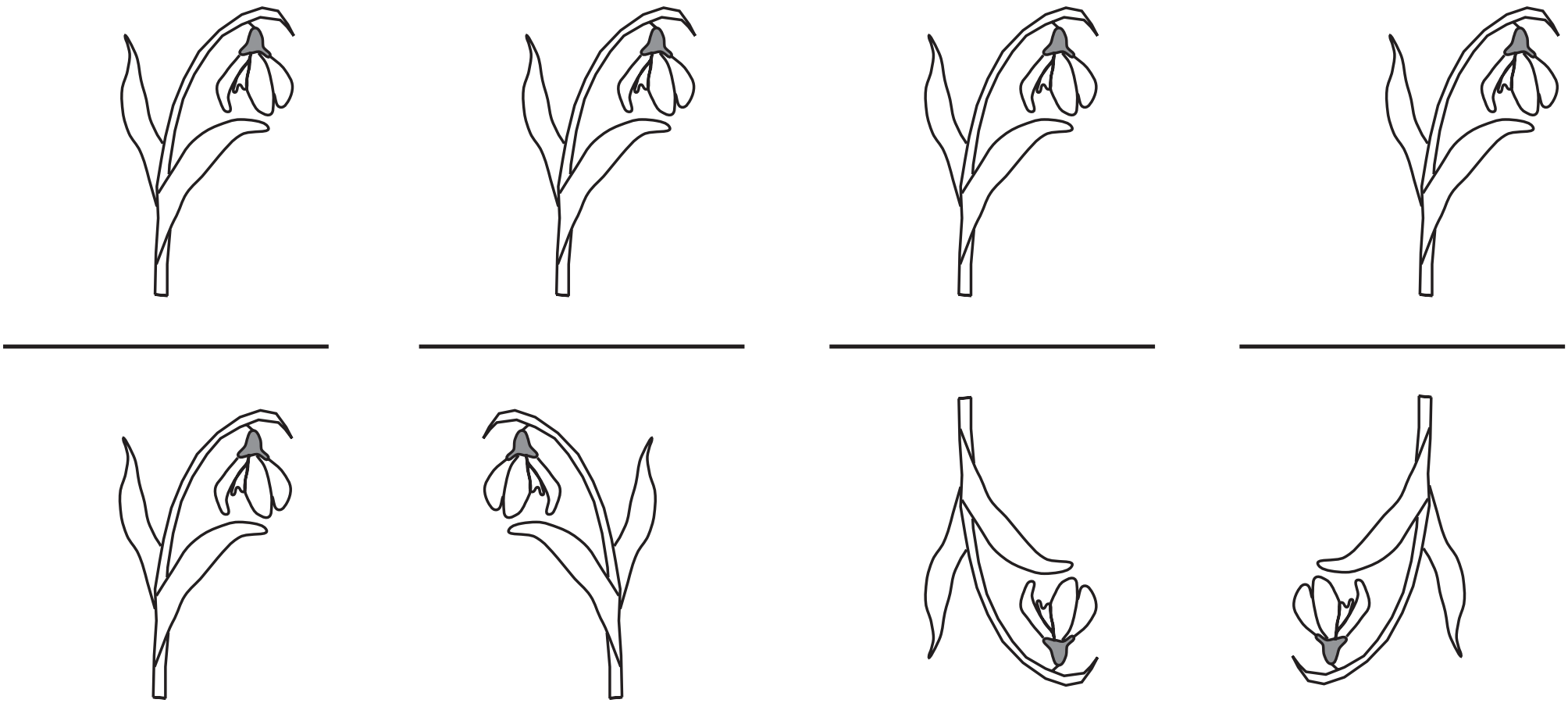

© CIMT, University of Exeter

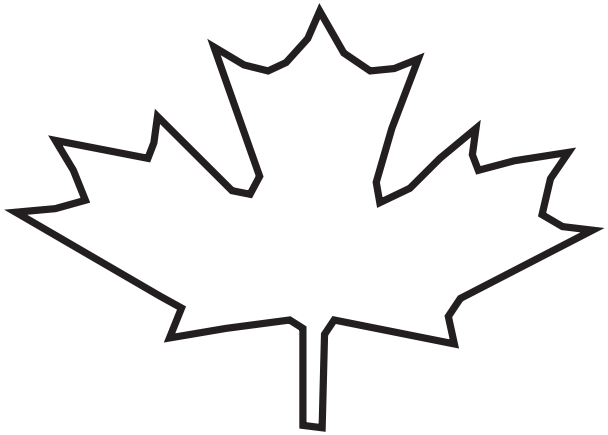

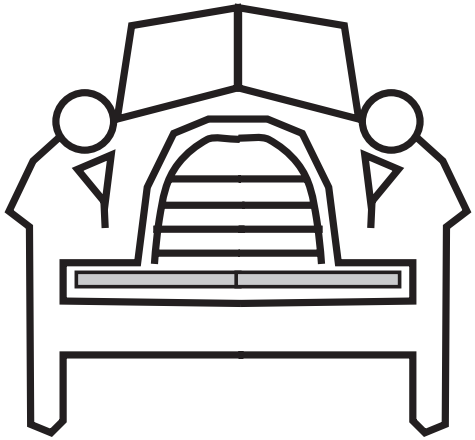

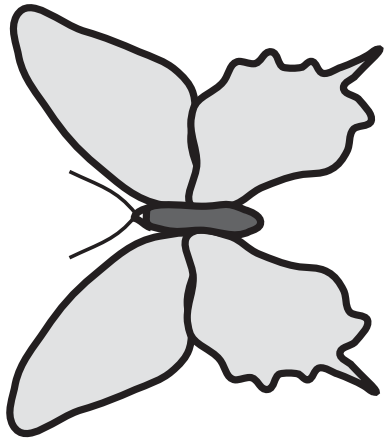

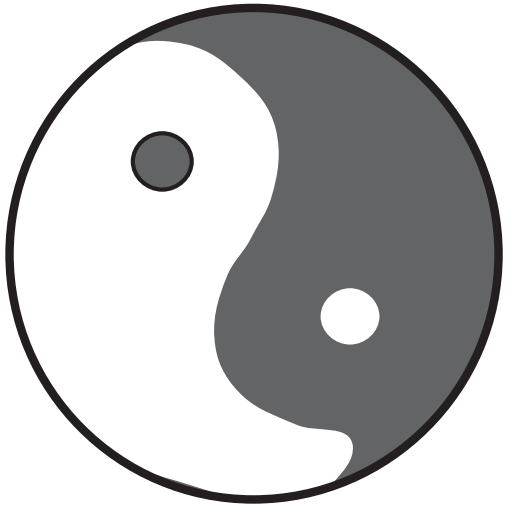

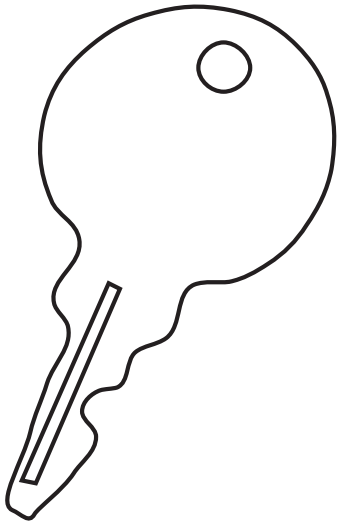

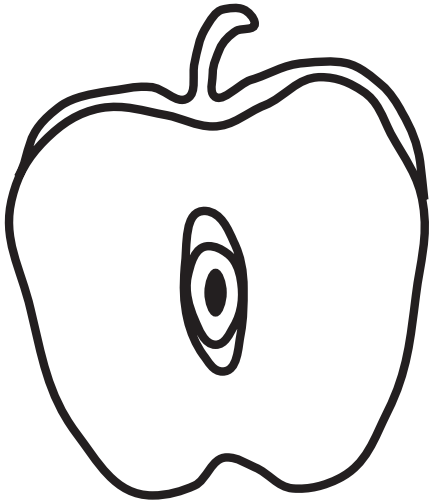

© CIMT, University of Exeter

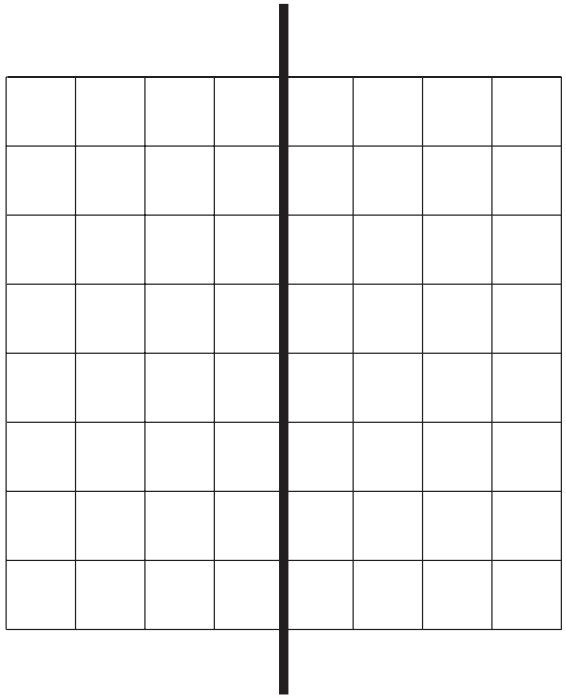

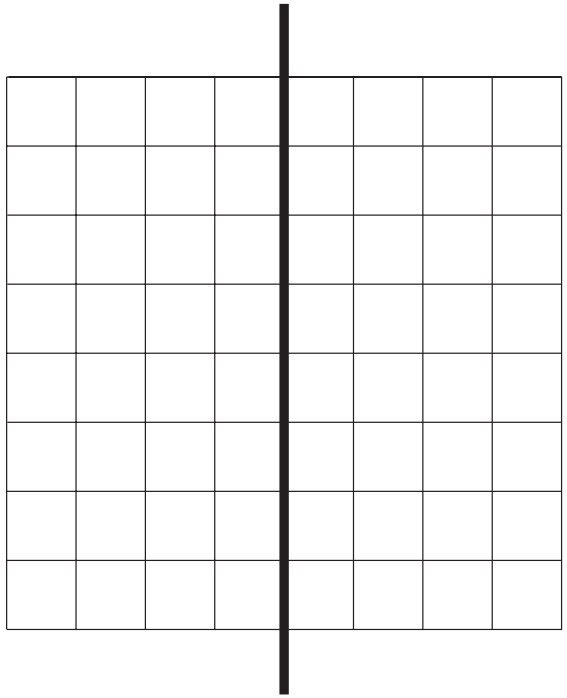

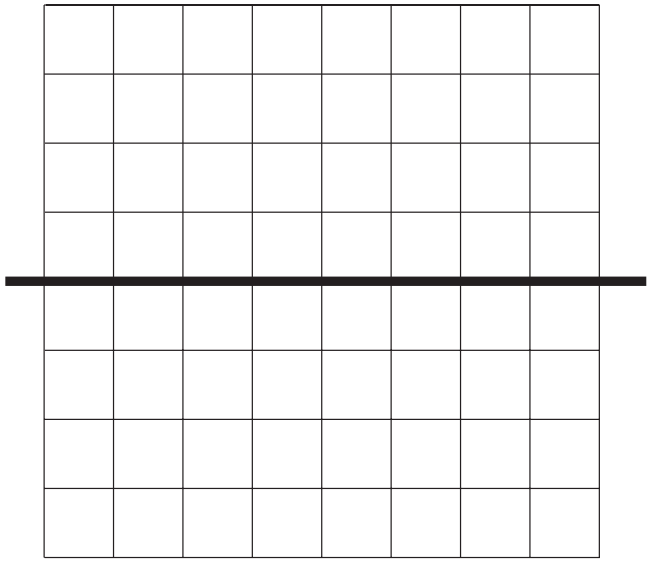

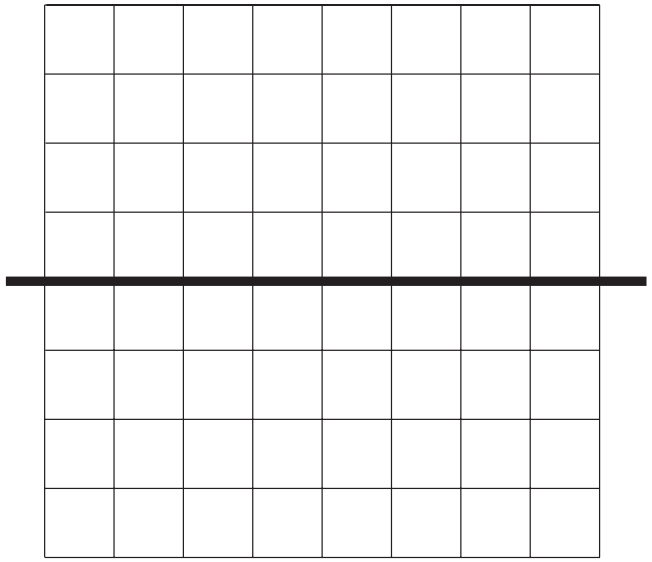

© CIMT, University of Exeter

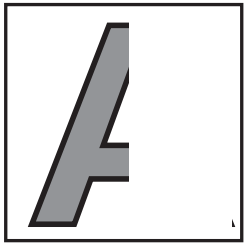

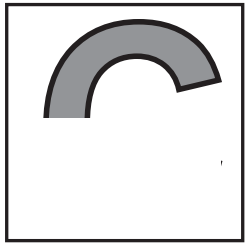

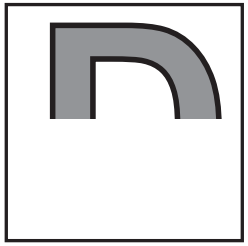

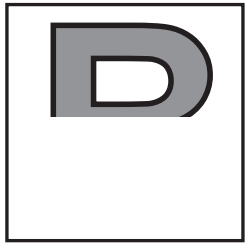

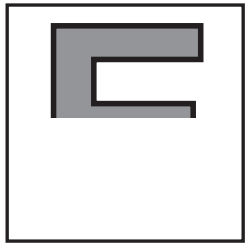

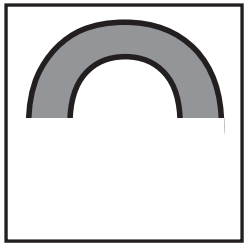

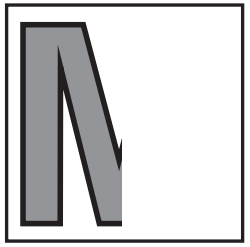

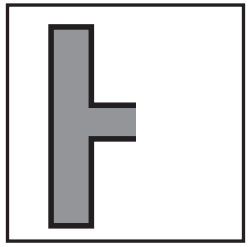

© CIMT, University of Exeter

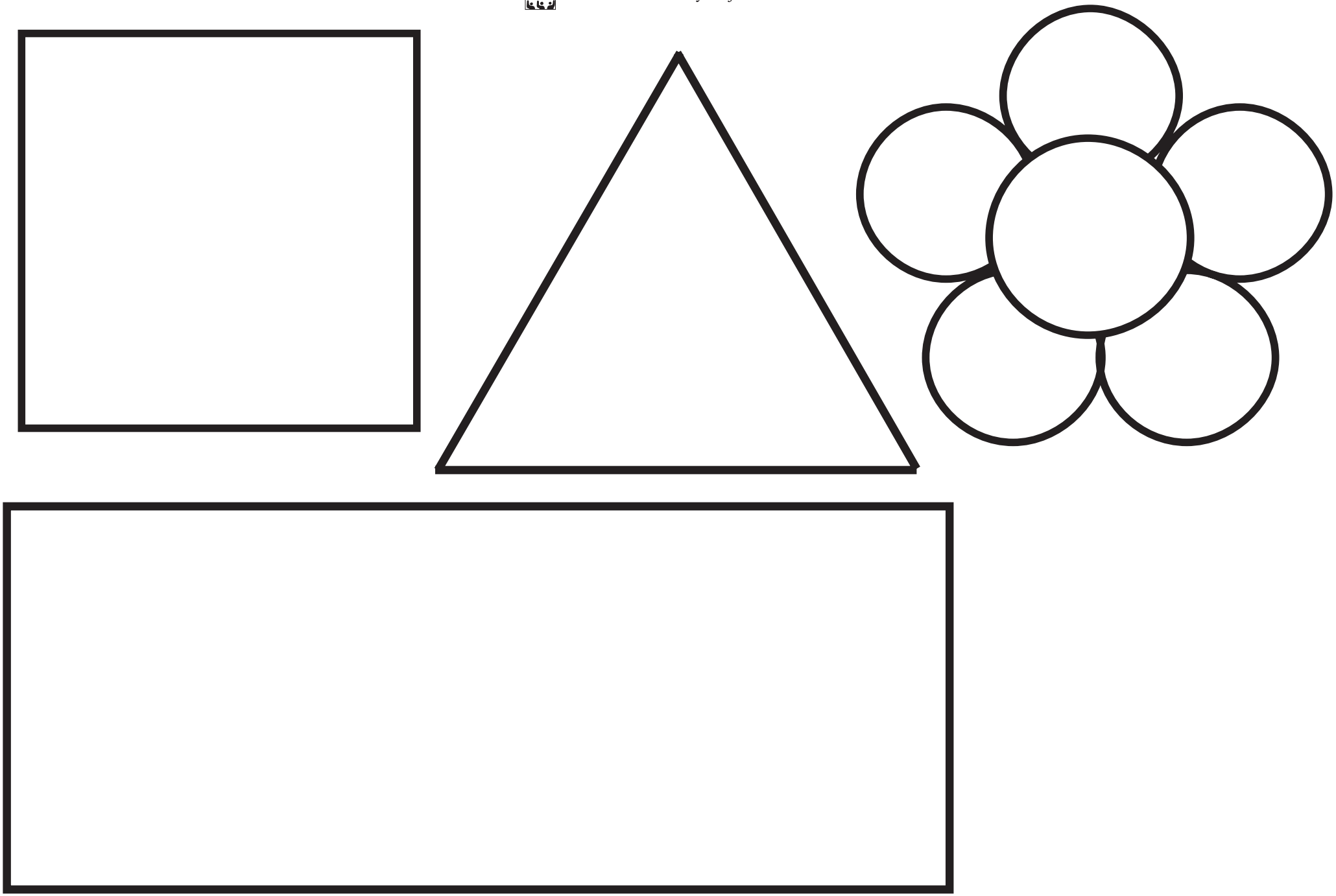

© CIMT, University of Exeter

Horas en un día

1 2 3 4 5 6 7 8 9 10 11 12 1 2 3 4 5 6 7 8 9 10 11 12

am | pm | am

LP 161/1

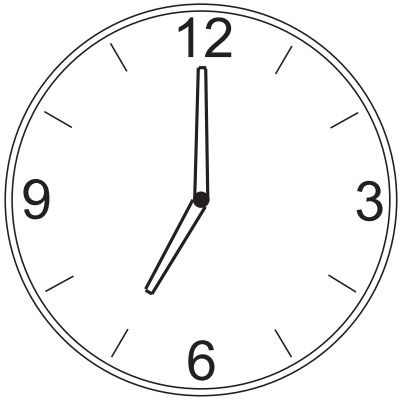

. . . . . horas

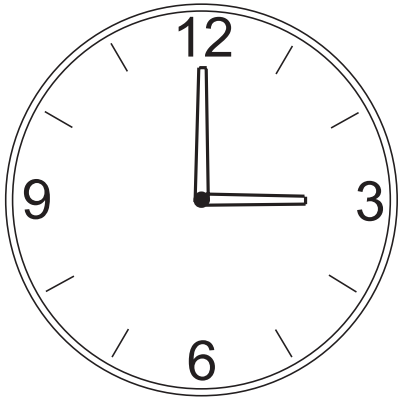

. . . . . horas

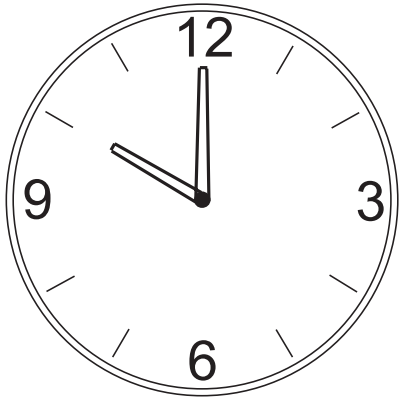

. . . . . horas

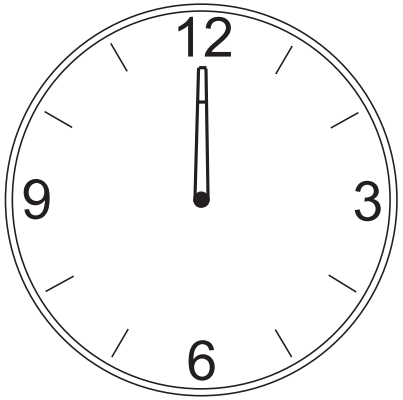

. . . . . horas

LP 161/2

© CIMT, University of Exeter

desayuno	a la escuela	Navidad
té	Año Nuevo	mañana
levantarse	Semana Santa	mediodía
ir a la cama	vacaciones de verano	medianoche

© CIMT, University of Exeter

tarde	almuerzo	cenar
ocaso	Día de los Enamorados	atardecer
noche	Día de Brujas	amanecer
medianoche	Independencia	alba

© CIMT, University of Exeter

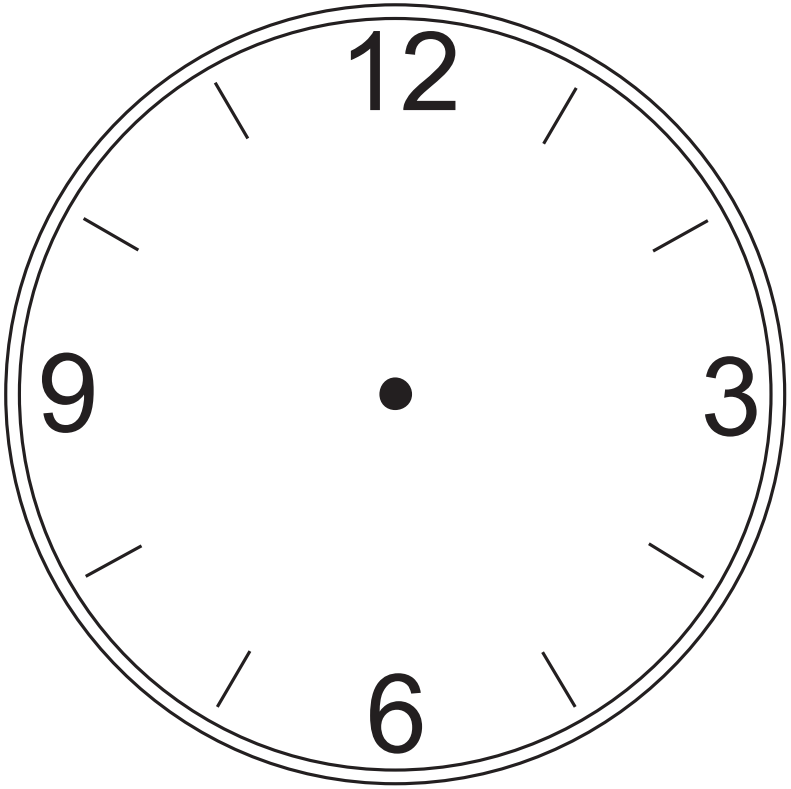

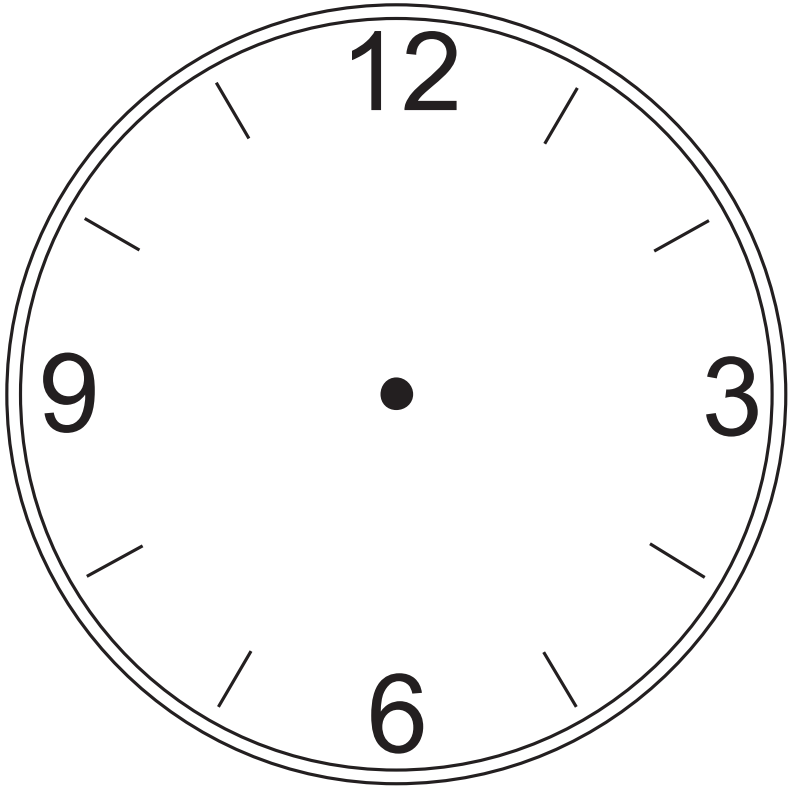

© CIMT, University of Exeter

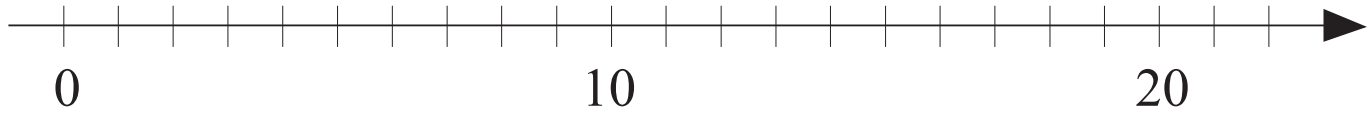

Escribe los números que faltan. Las flechas significan: $\xrightarrow{+2}$

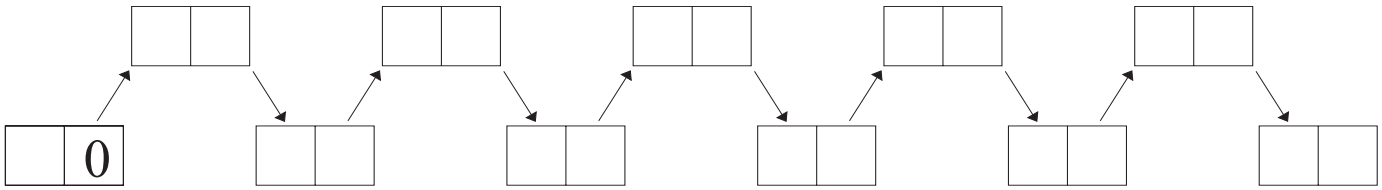

Las flechas significan: $\xrightarrow{+2}$

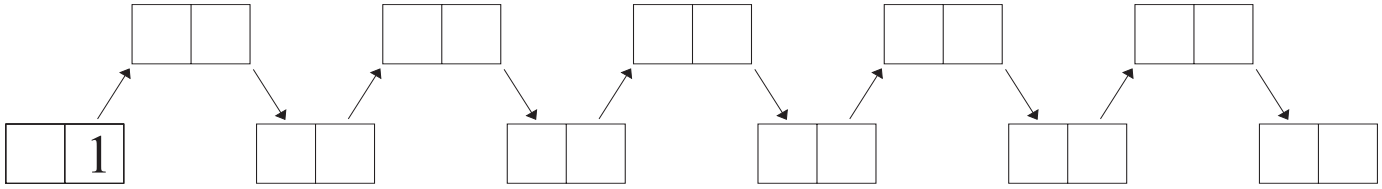

Las flechas significan: $\xrightarrow{-2}$

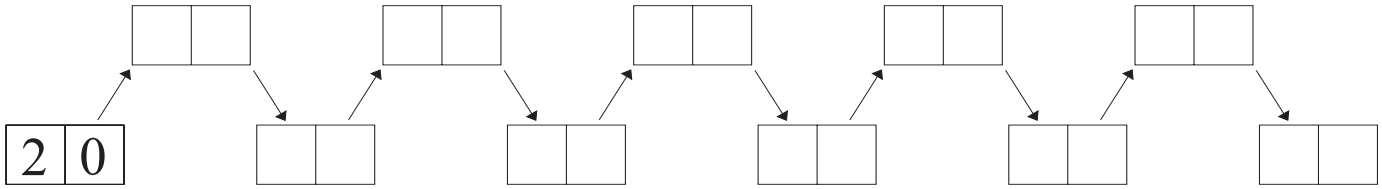

Las flechas significan: $\xrightarrow{-2}$

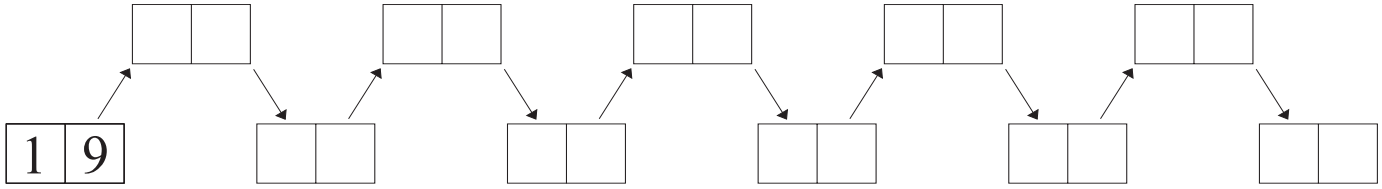

© CIMT, University of Exeter

el antecesor	7			13				0	10		
número	8	3	13			10					
el sucesor	9				13		20				

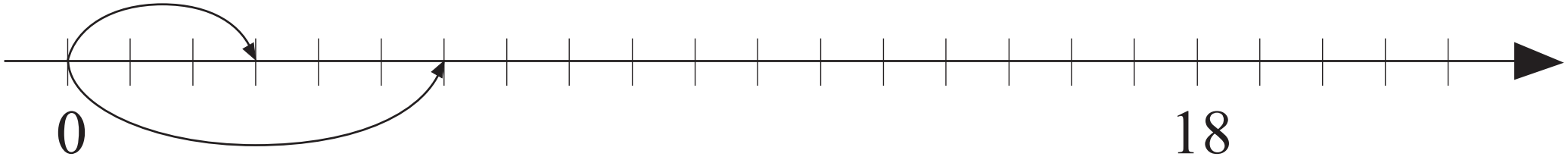

LP 163/5

LP 163/7

© CIMT, University of Exeter

a)

1 $\xrightarrow{+\,3}$ ☐☐ $\xrightarrow{+\,3}$ ☐☐ $\xrightarrow{\square\square}$ ☐☐ $\xrightarrow{\square\square}$ ☐☐ $\xrightarrow{\square\square}$ ☐☐

b)

☐ $\xrightarrow{\square\square}$ ☐☐ $\xrightarrow{\square\square}$ ☐☐ $\xrightarrow{+\,3}$ 11 $\xrightarrow{+\,3}$ ☐☐ $\xrightarrow{\square\square}$ ☐☐

c)

18 $\xrightarrow{+\,2}$ ☐☐ $\xrightarrow{-\,3}$ ☐☐ $\xrightarrow{+\,2}$ ☐☐ $\xrightarrow{-\,3}$ ☐☐ $\xrightarrow{\square\square}$ ☐☐

© CIMT, University of Exeter

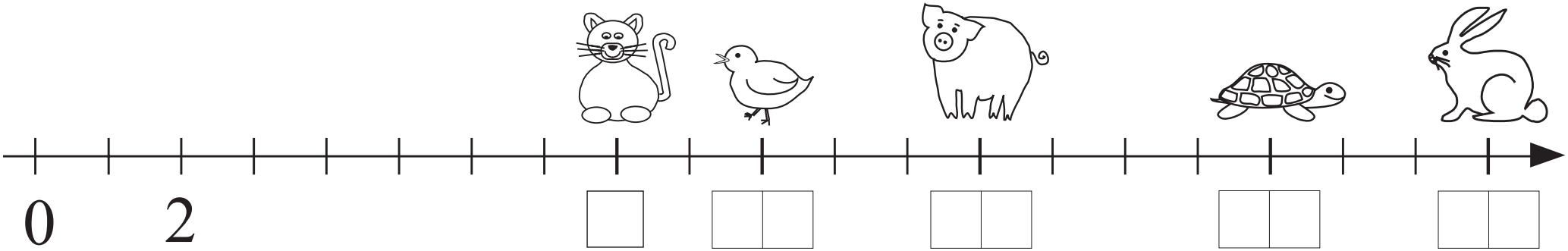

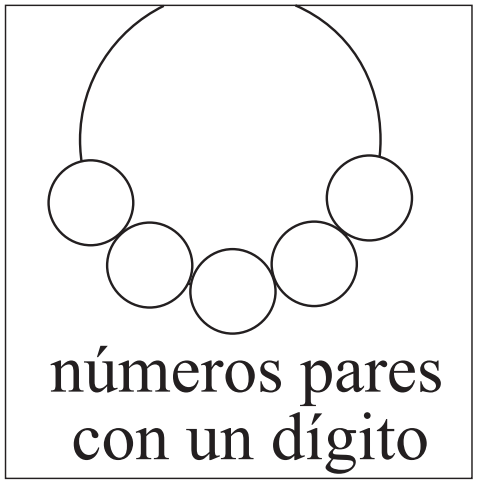

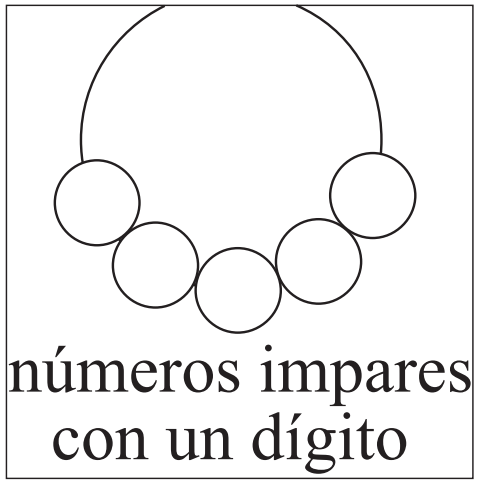

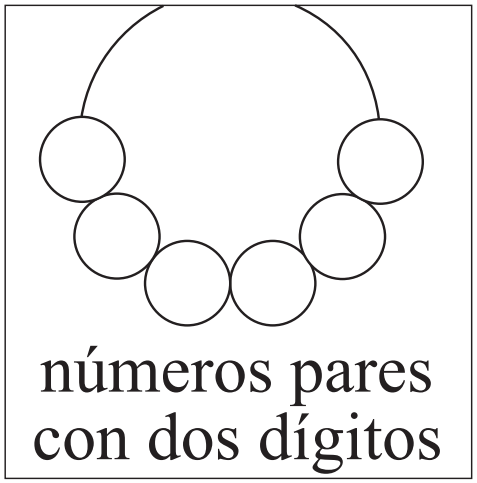

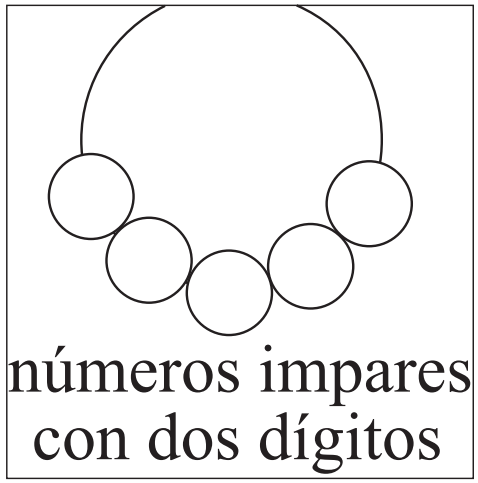

LP 166/2

1 15 7 5 16 2 19 4 14 20 3

10 13 12 9 18 6 17 11 8 0

LP 166/3

© CIMT, University of Exeter

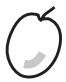 = 1p

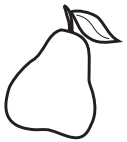 = 5p

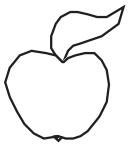 = 4p

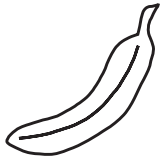 = 6p

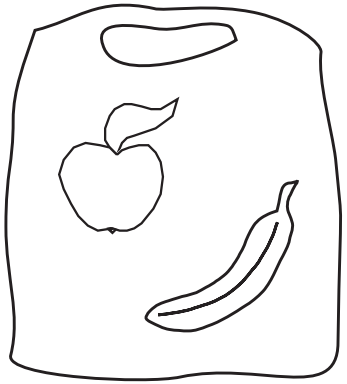

Vale

10 1

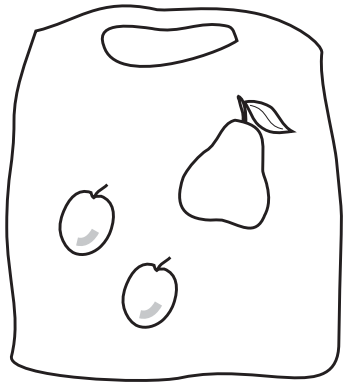

Rafa

10 1

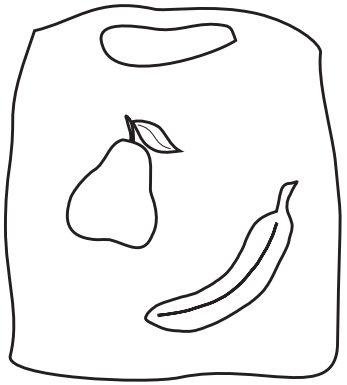

Coni

10 1

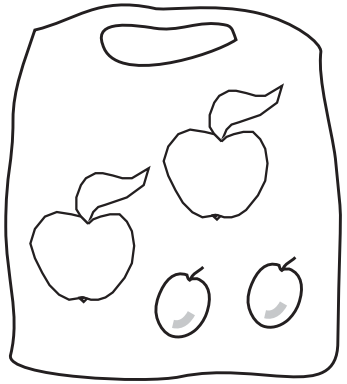

Leo

10 1

© CIMT, University of Exeter

Camino de la hormiga desde:	*en el dibujo*	*en la vida real*
la rosa a la margarita	cm	cm
la margarita a la gota	cm	cm
la gota a la rosa	cm	cm
Largo total del camino	cm	cm

© CIMT, University of Exeter

a	4	5			5	4	6		8	3	12		4	3	1
b	5	5	3	9		4	6	7	9		3	7			1
c	10		13	9	6			8		8		7	9	9	

© CIMT, University of Exeter

a)

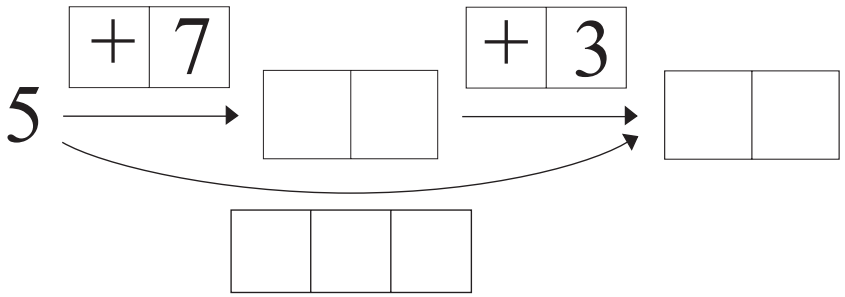

b)

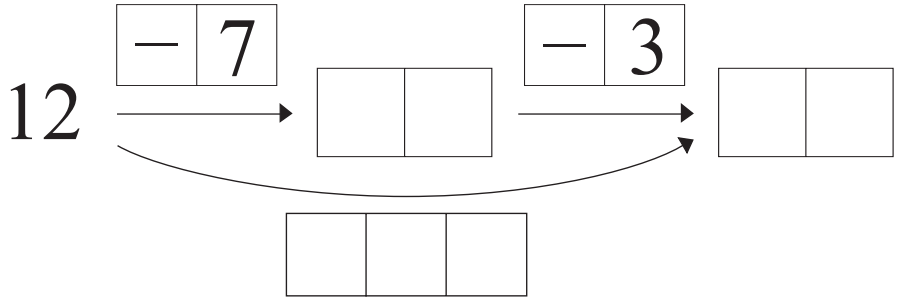

c)

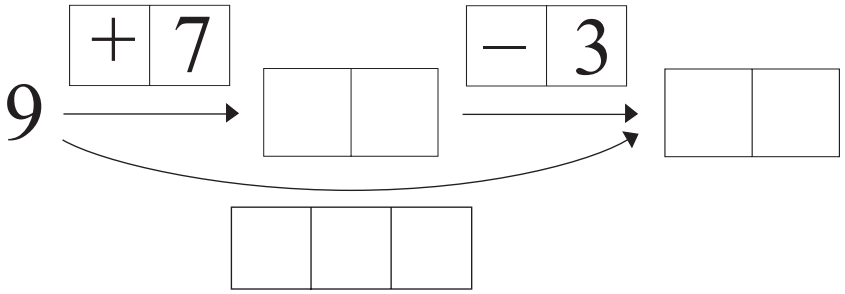

d)

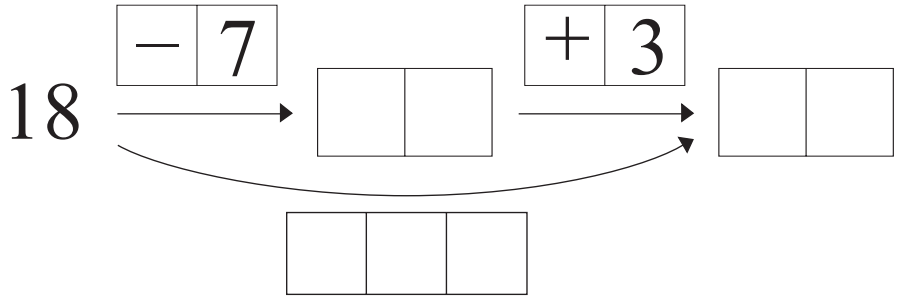

e)

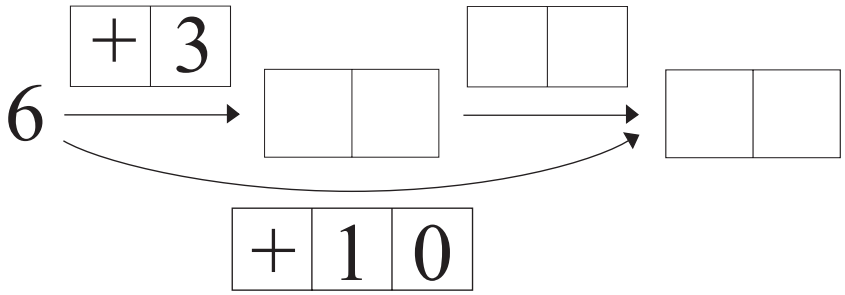

f)

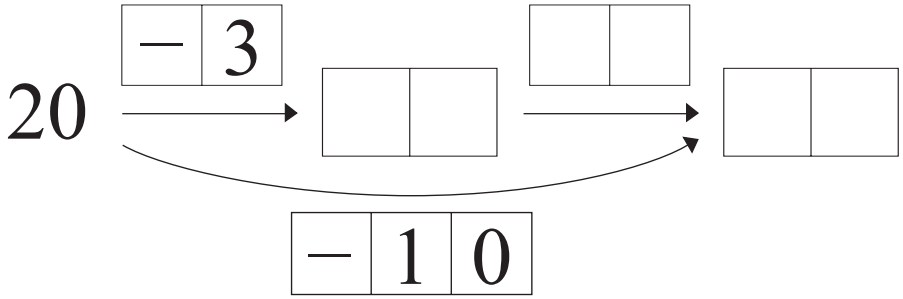

© CIMT, University of Exeter

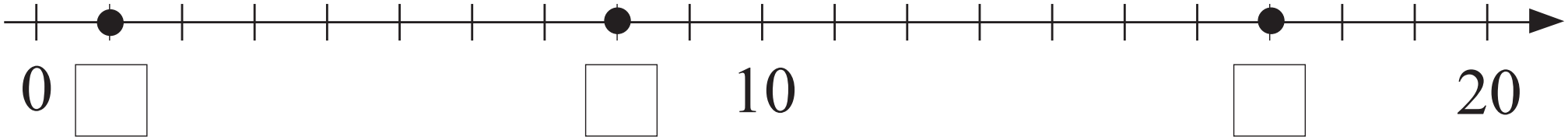

$18 - 9$ $\square$

$6 + 7$ $\square$

$8 + 5 - 3$ $\square$

© CIMT, University of Exeter

5 + 6	3 + 8	20 – 1	4 + 6	14 – 3	17 – 2	18 – 1
8 + 5	9 – 2	10 + 2	5 + 5	15 + 5	8 – 5	7 + 6
3 + 10	13 – 1	6 + 6	16 – 4	12 – 2	19 – 3	10 + 7
10 + 5	13 + 2	20 – 6	19 – 5	7 + 7	10 + 9	12 + 5
3 + 2	8 + 4	15 – 5	20 – 8	8 + 8	9 + 9	4 + 5

PB170/1

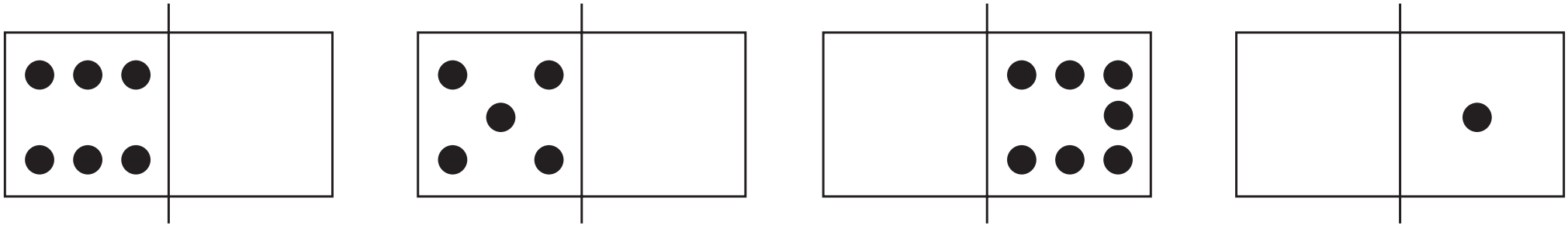

PB170/4

© CIMT, University of Exeter

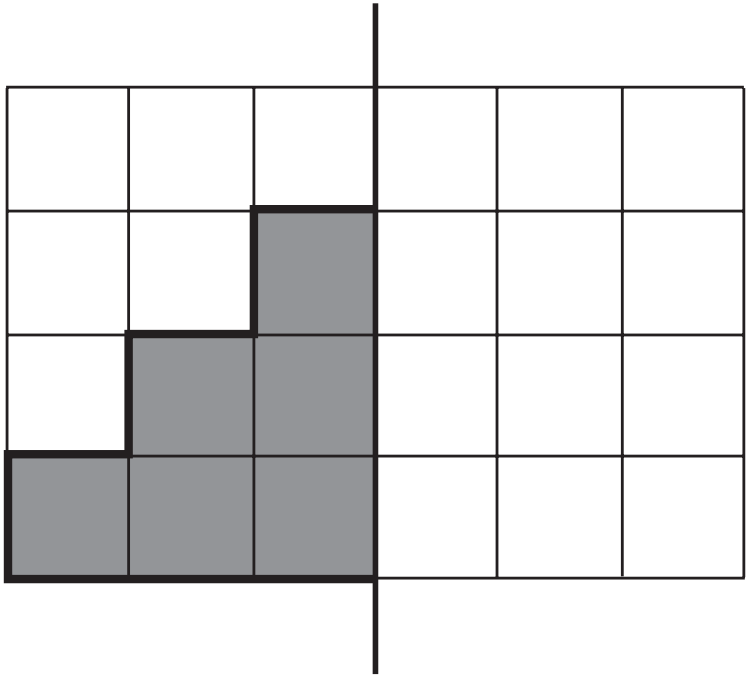

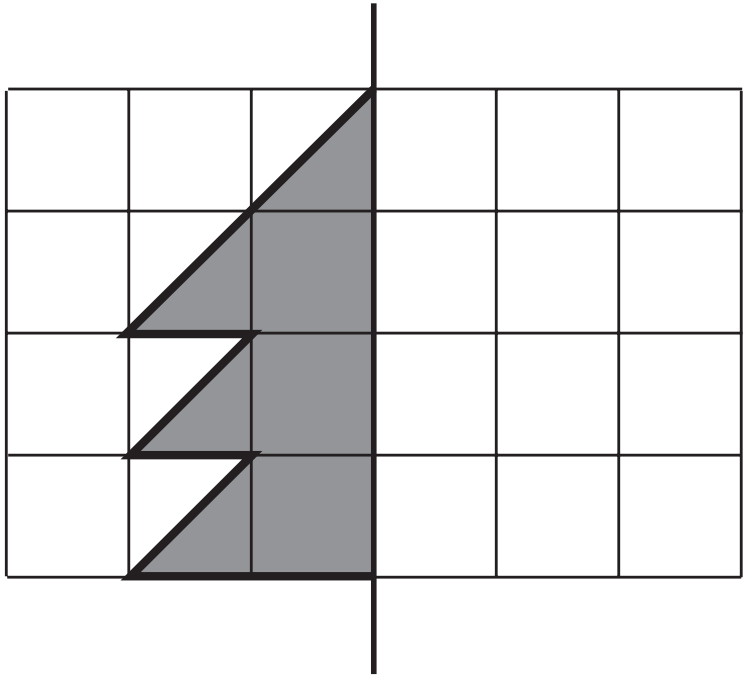

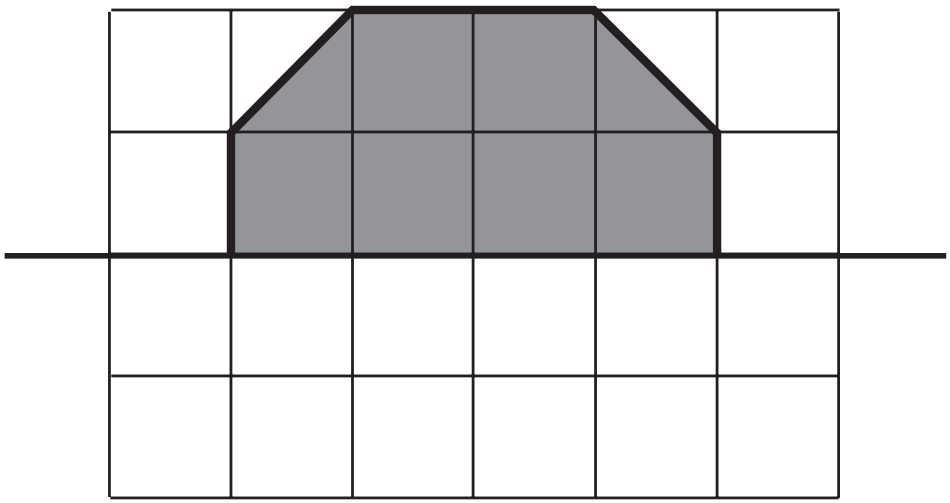

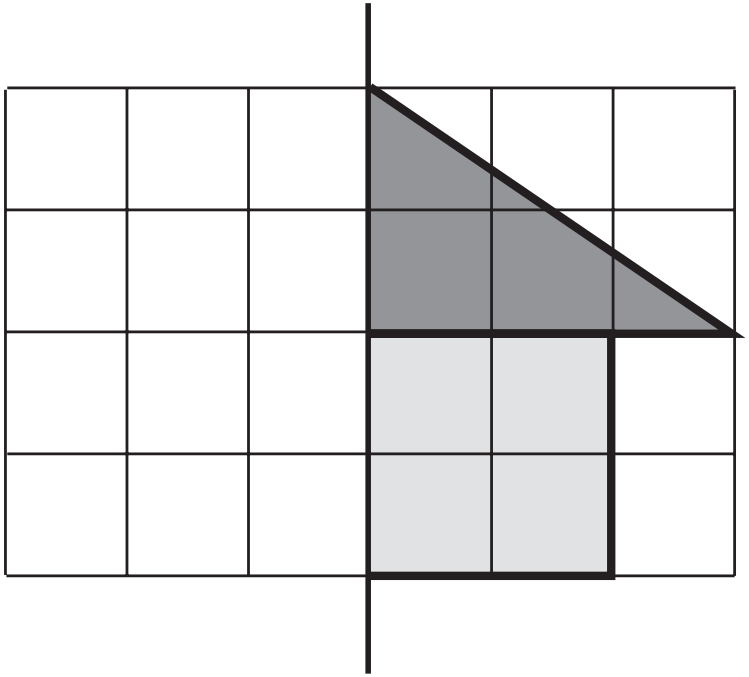

© CIMT, University of Exeter

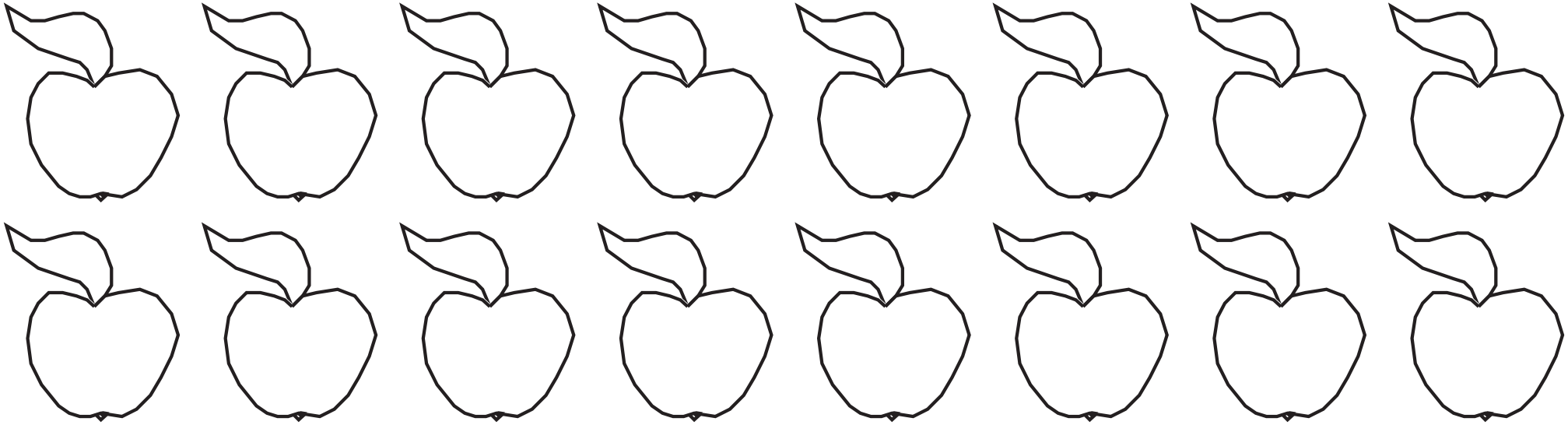

LP 172/5

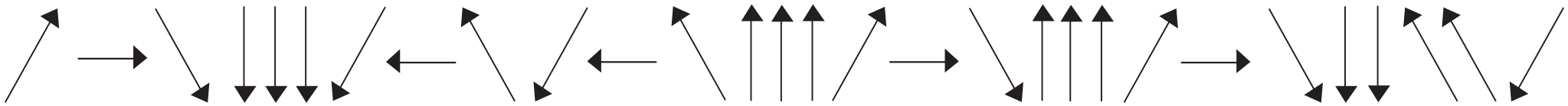

LP 172/7a

© CIMT, University of Exeter

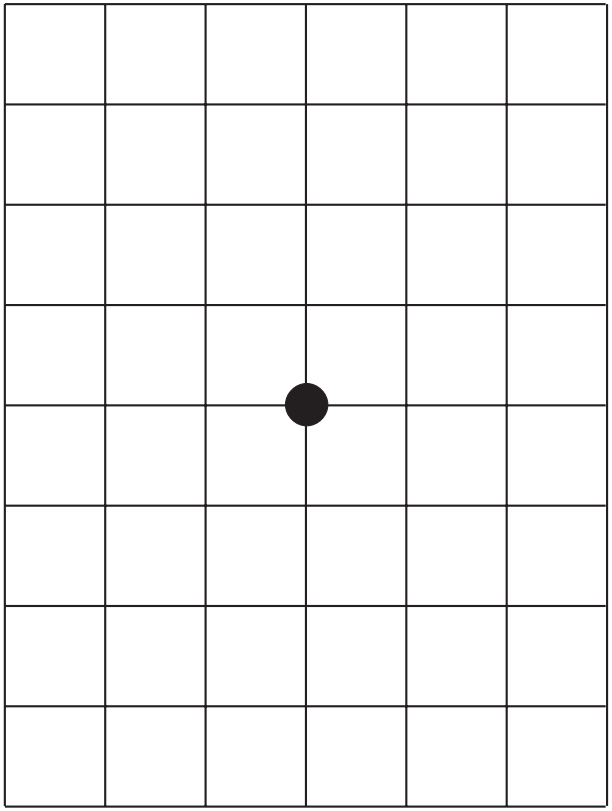

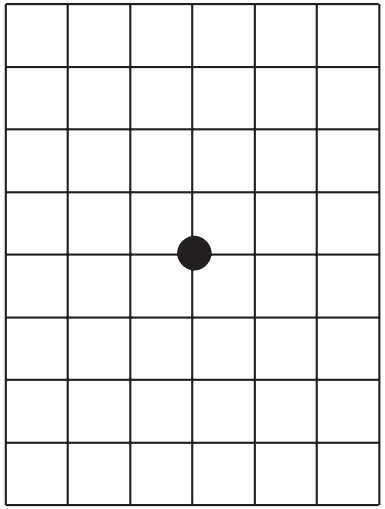

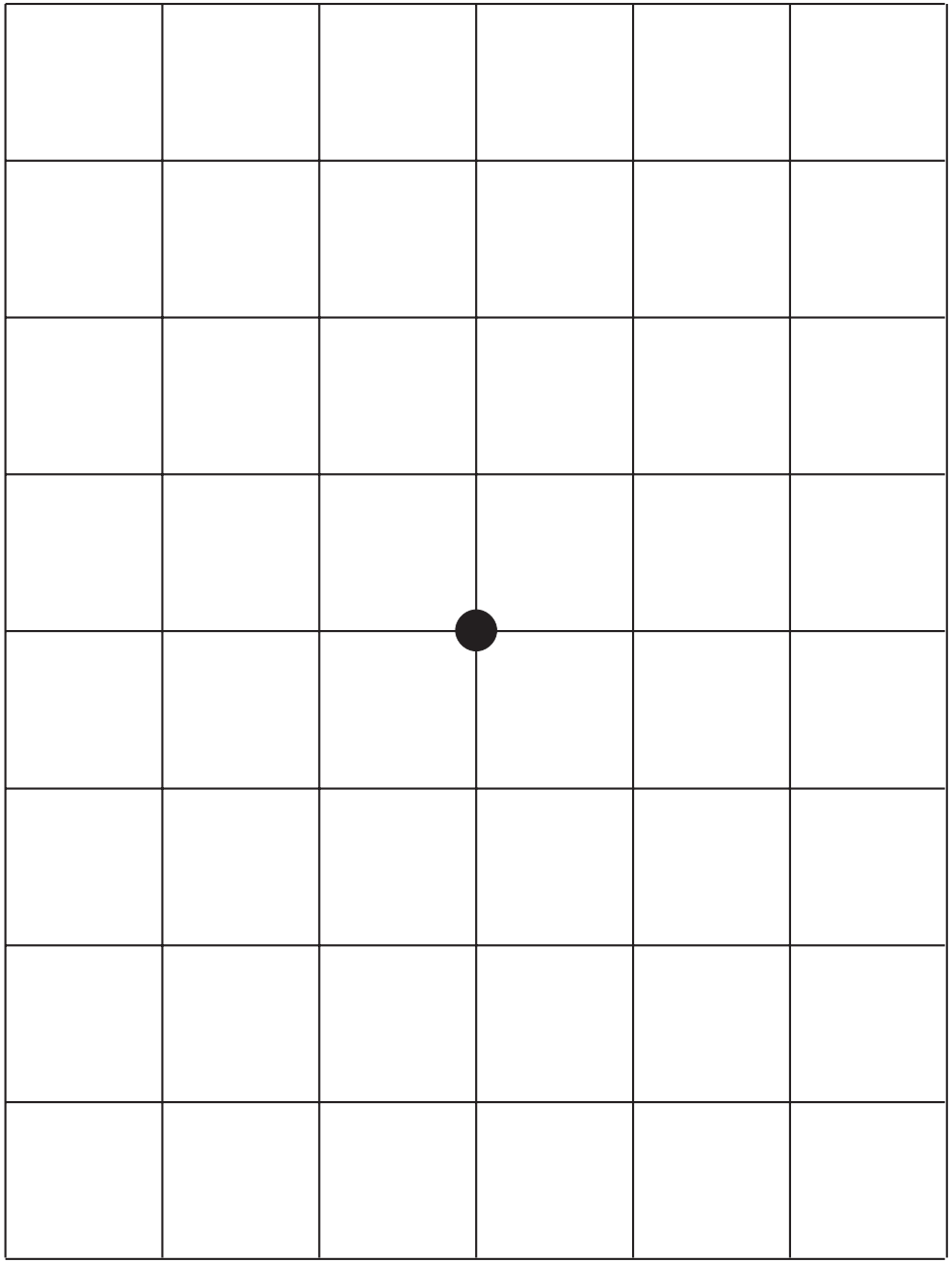

© CIMT, University of Exeter

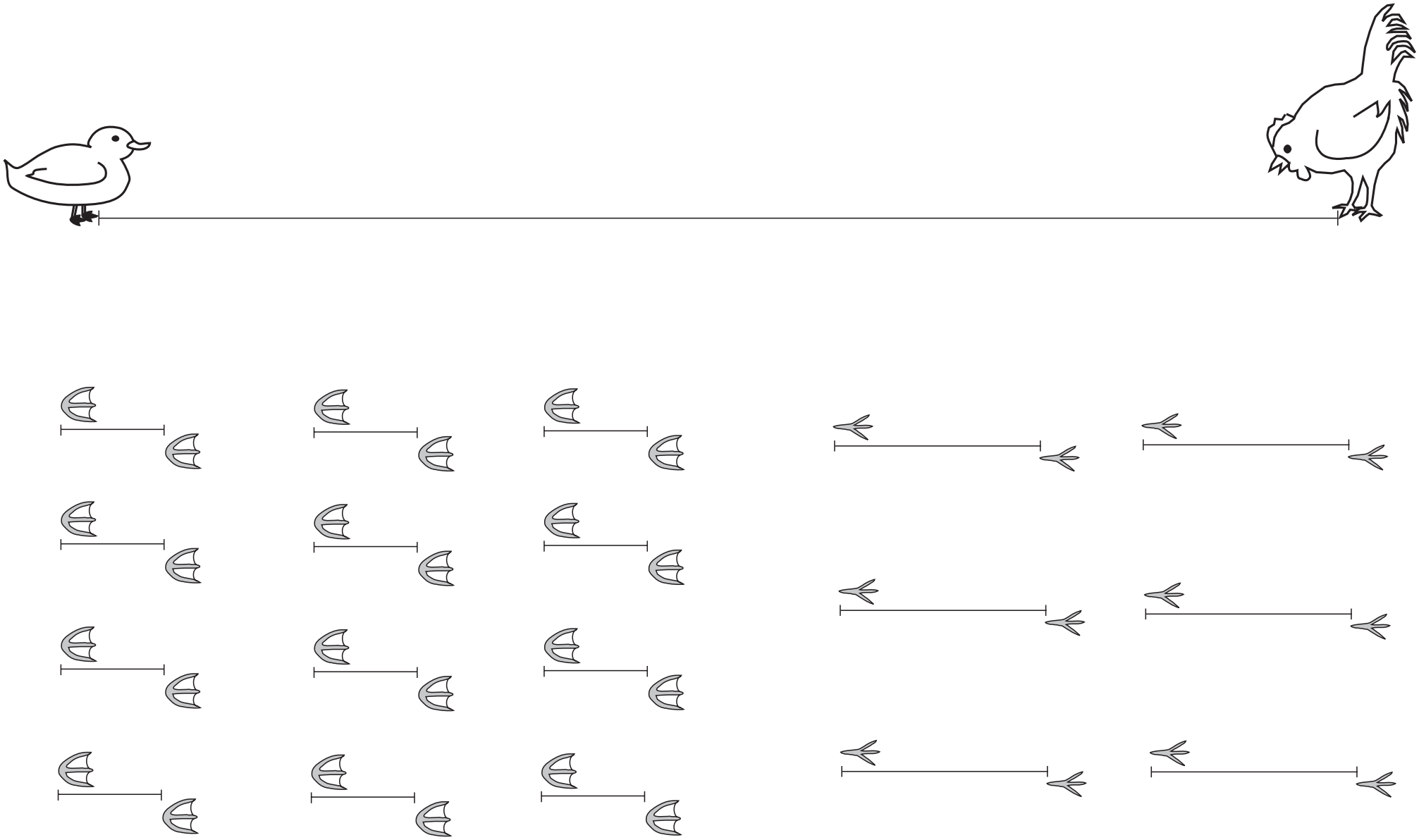

© CIMT, University of Exeter

A															
N															

LP 174/2

Valentina

Elisa

Carla

Valeria

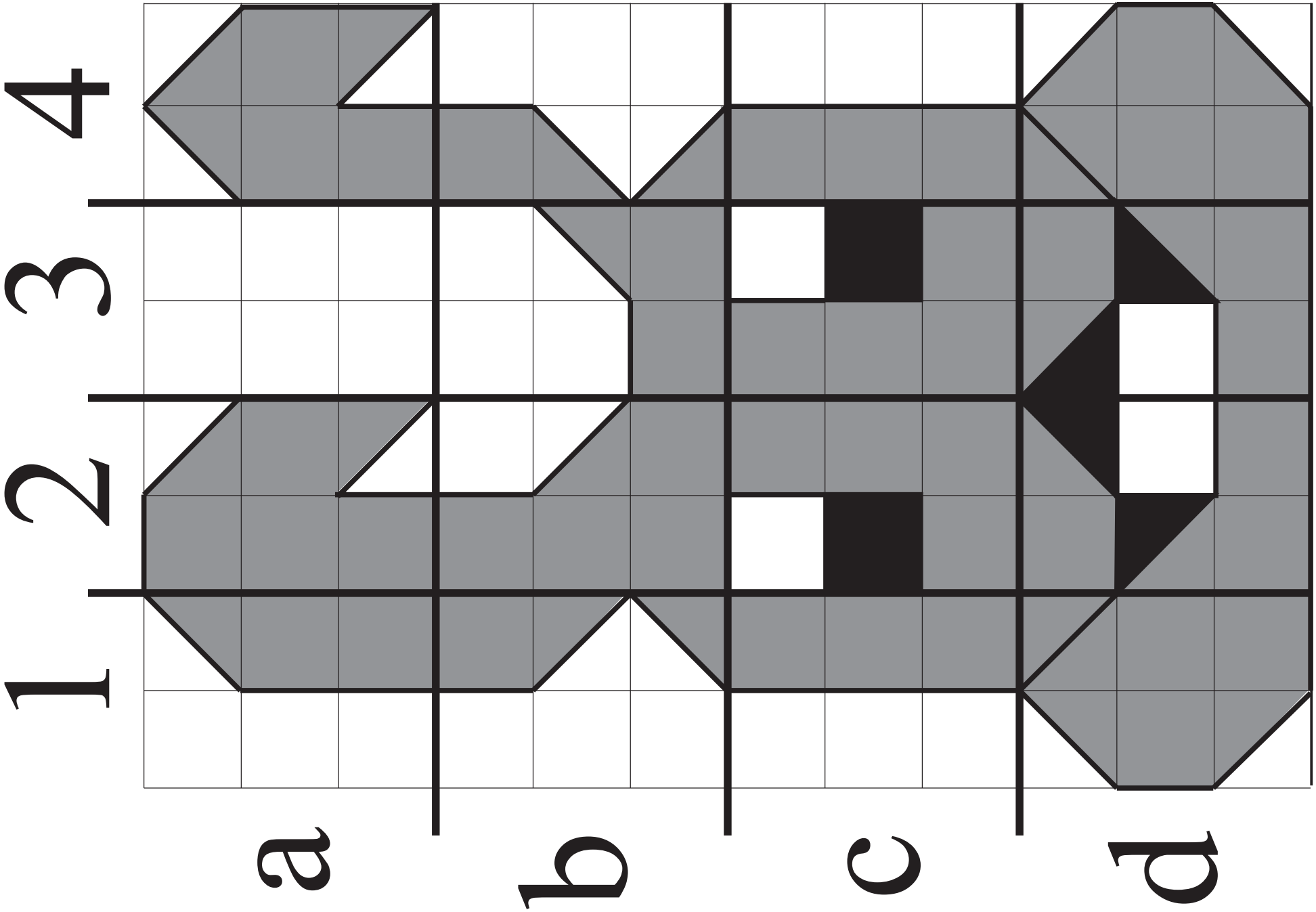

LP 174/3

© CIMT, University of Exeter

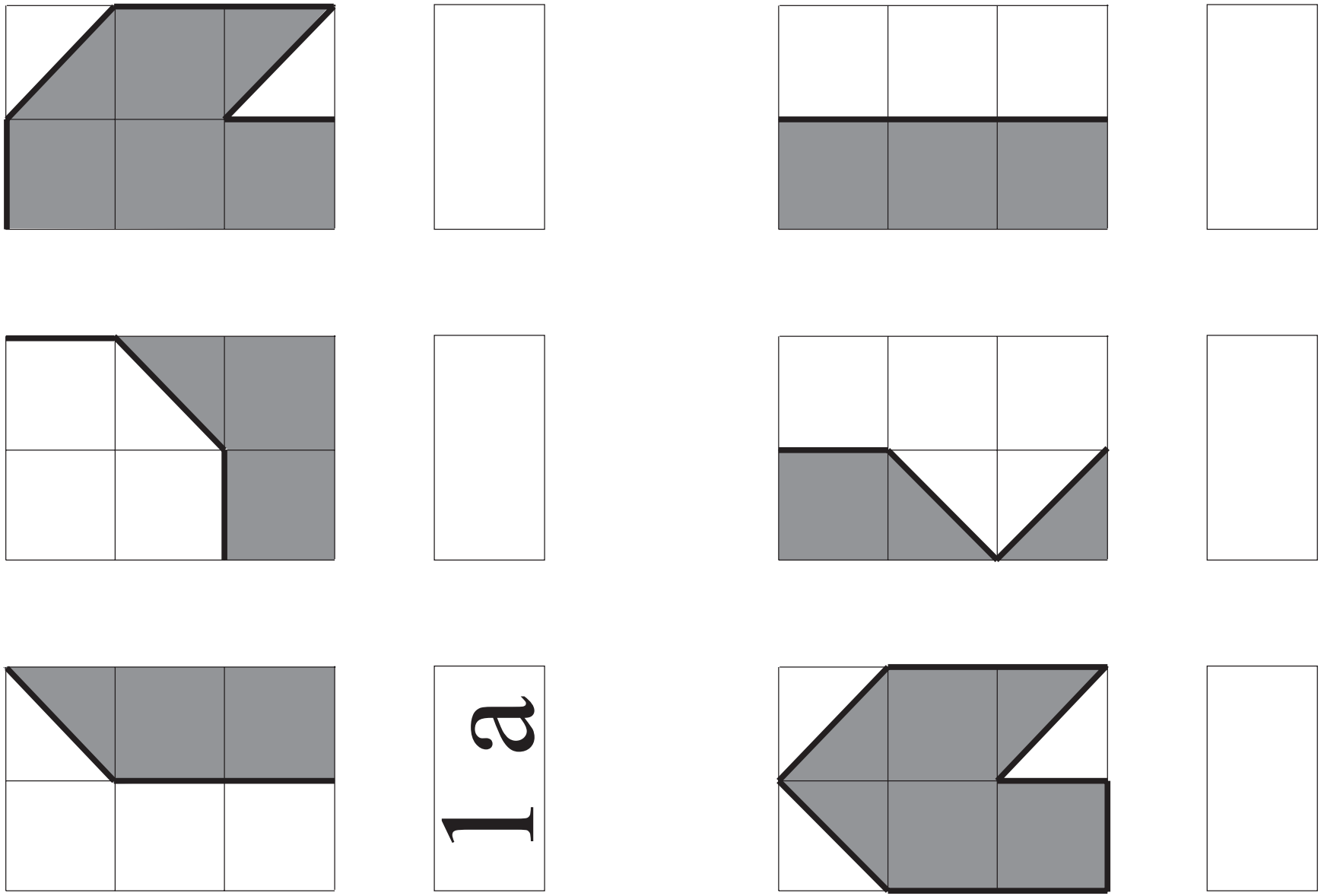

LP 174/7a

© CIMT, University of Exeter

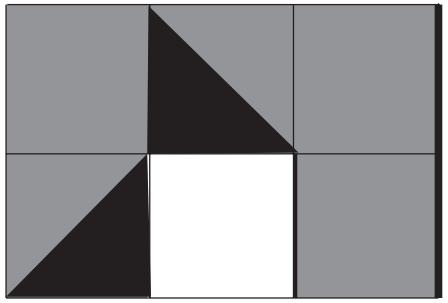

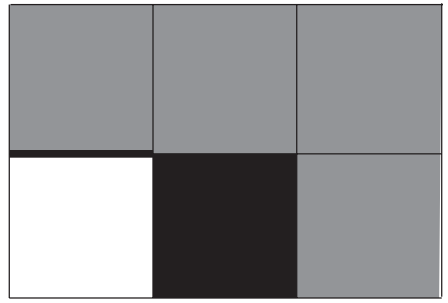

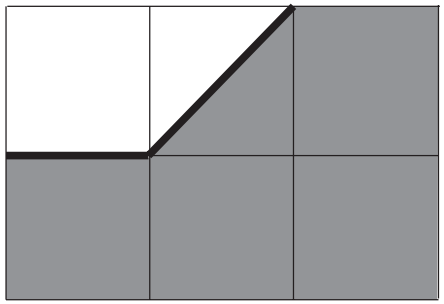

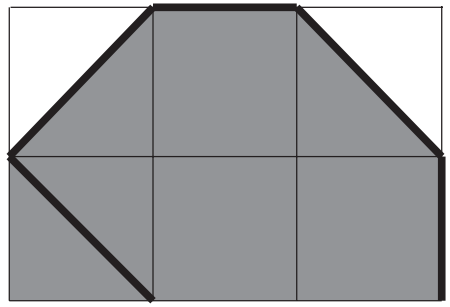

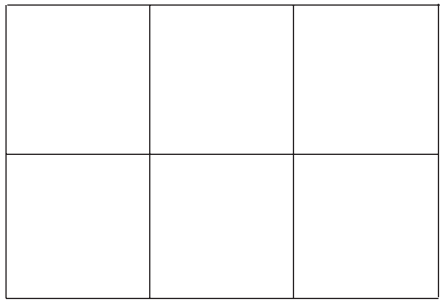

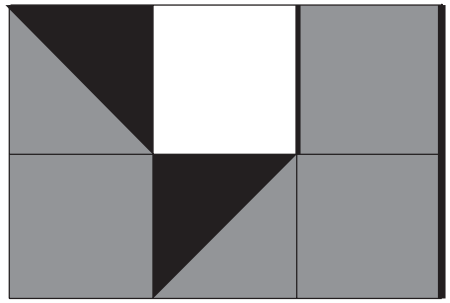

LP 174/7b

© CIMT, University of Exeter

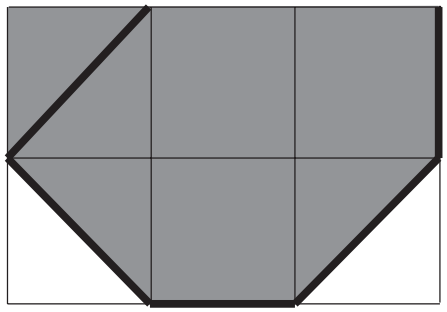

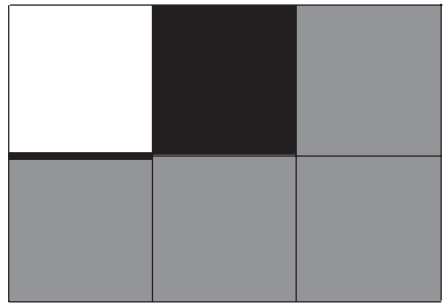

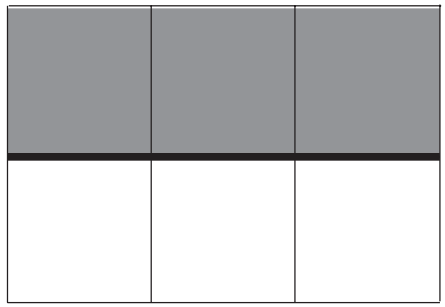

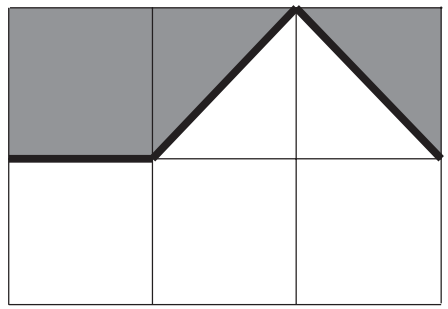

LP 174/7c

© CIMT, University of Exeter

© CIMT, University of Exeter